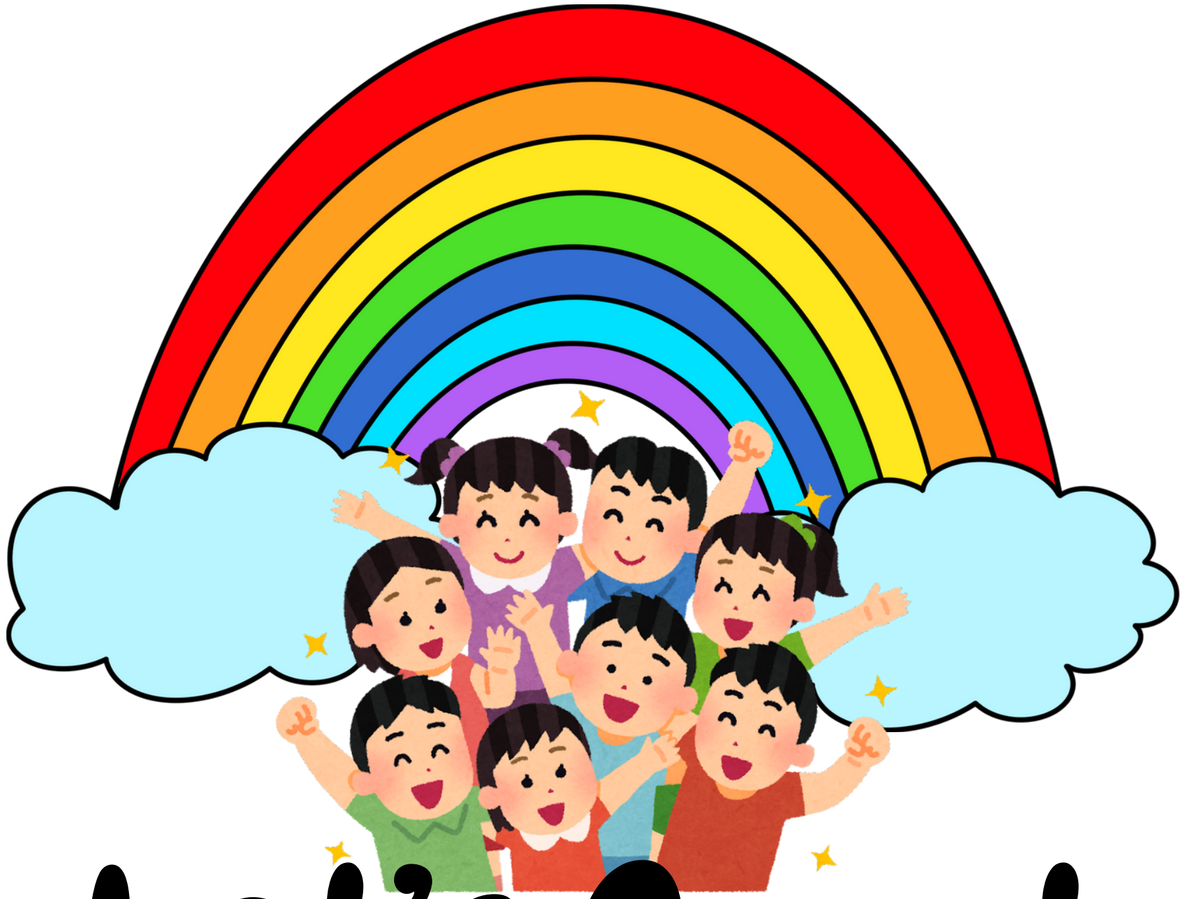

Let's Count

Count each set of objects. Write the number on your whiteboard and hold it up.

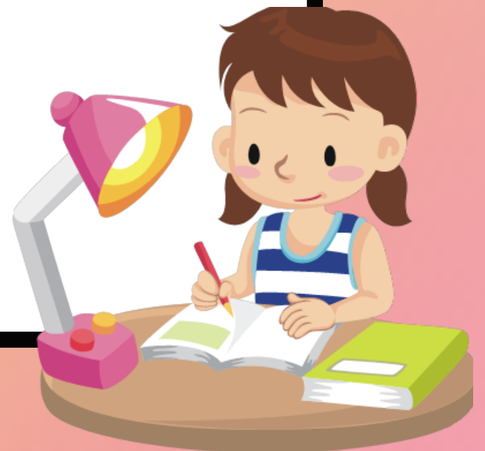

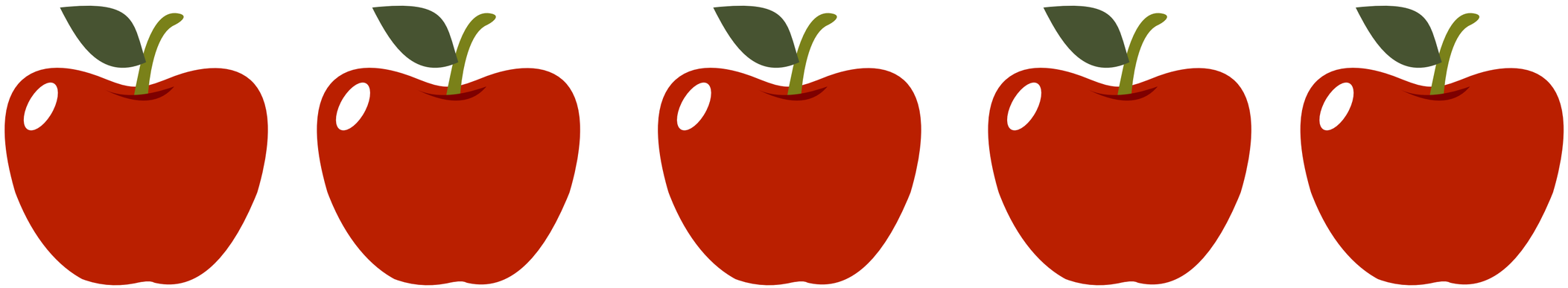

The correct answer will be shown after everyone has their whiteboards in the air.

5

FIVE

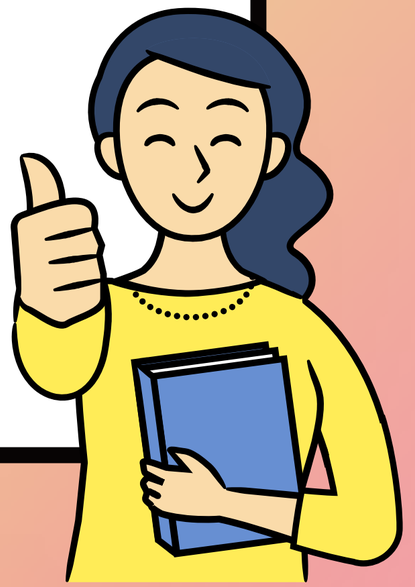

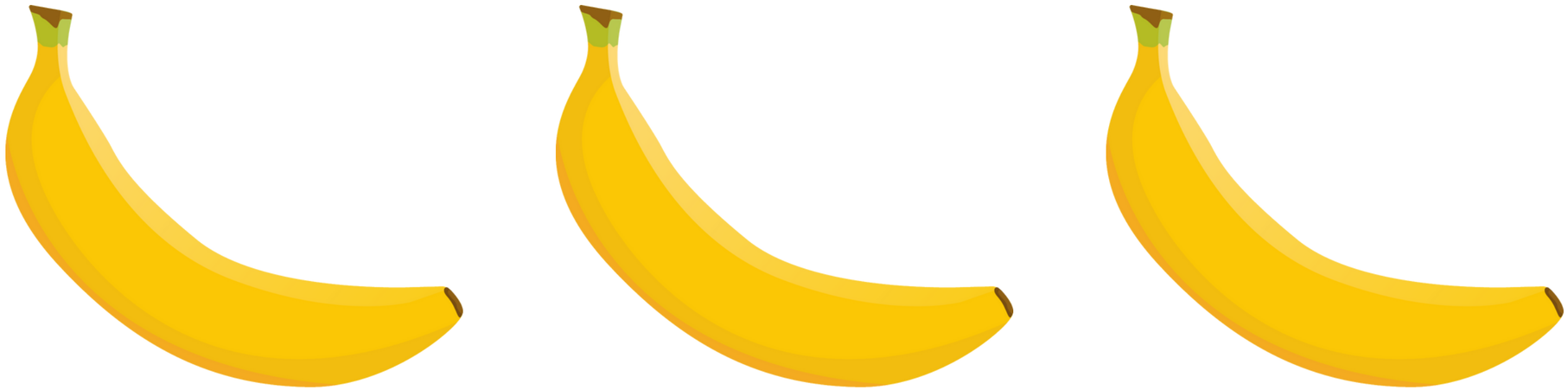

3

THREE

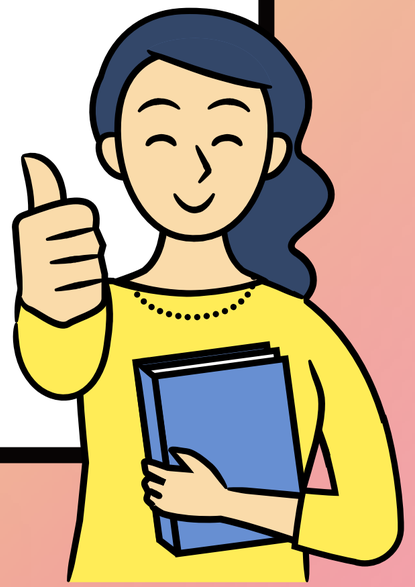

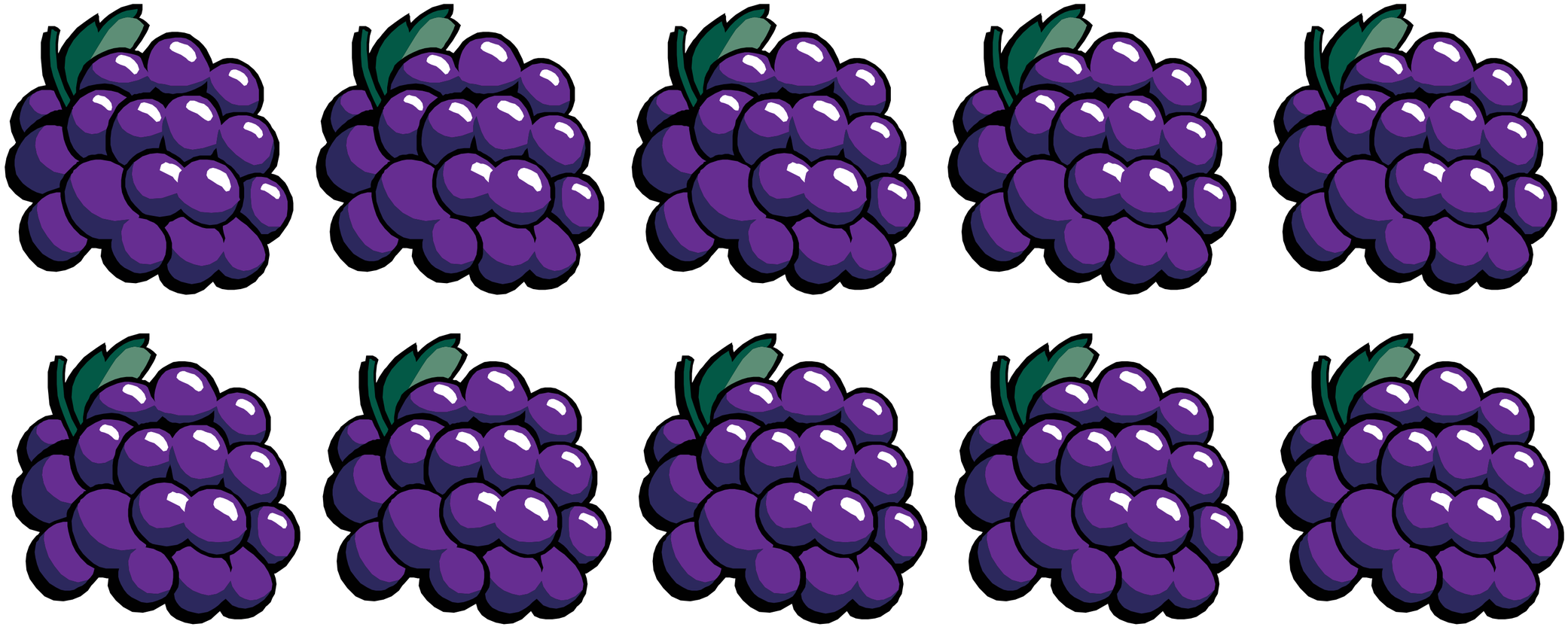

10

TEN

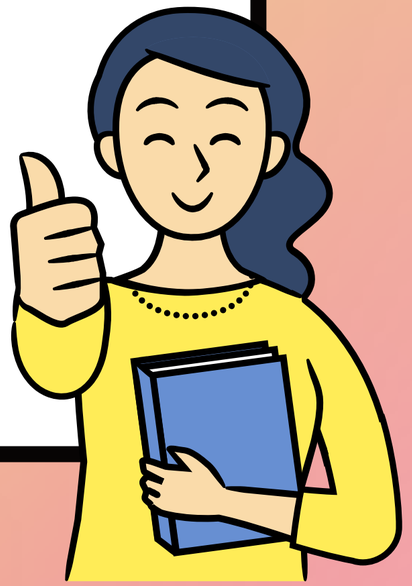

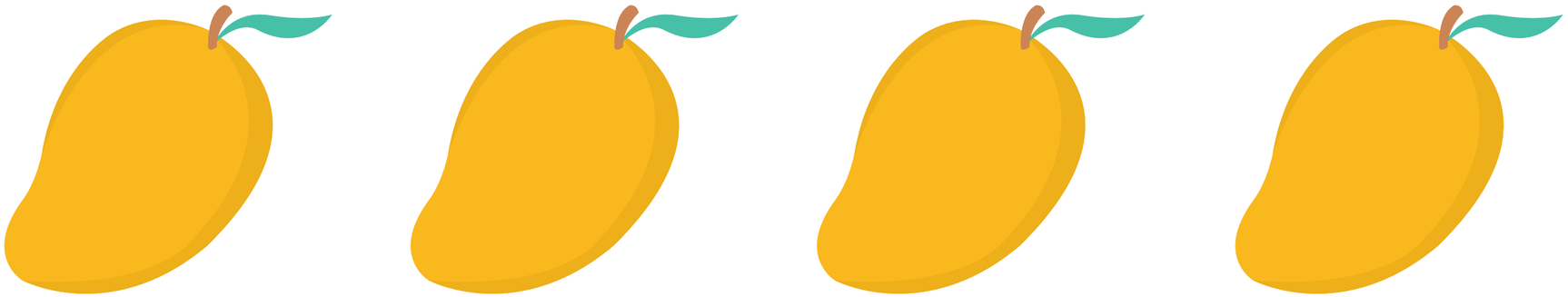

4

FOUR

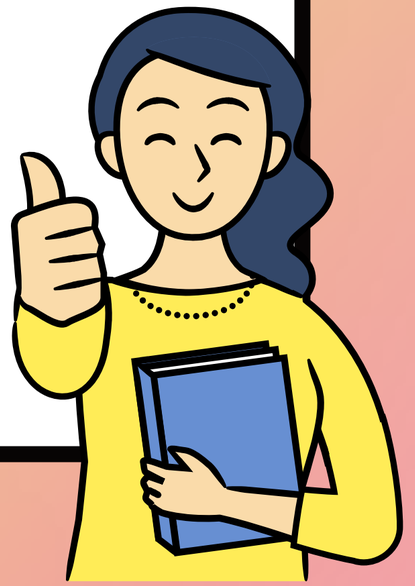

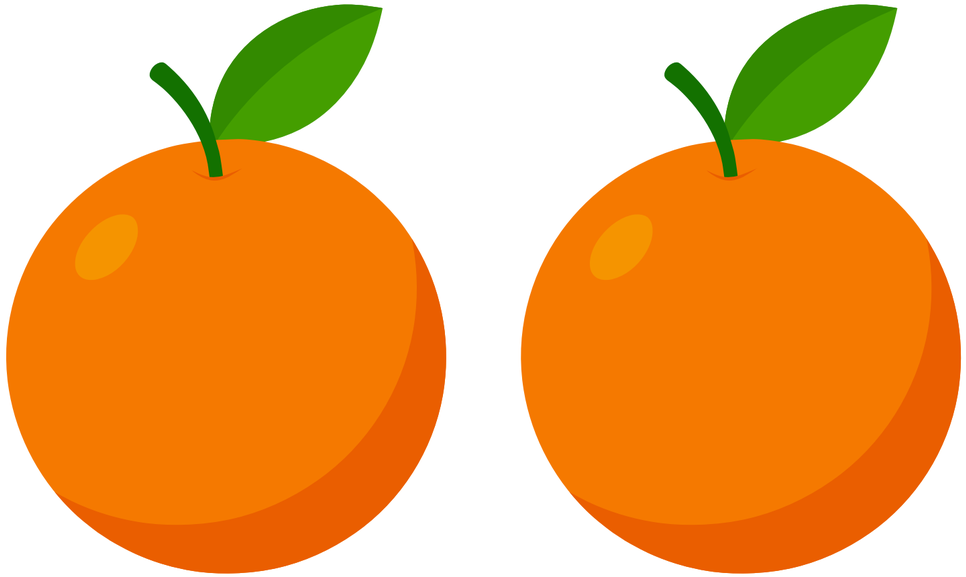

2

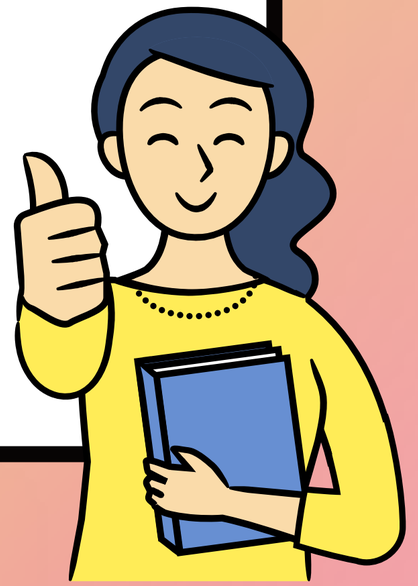

TWO