COUNT WITH ME

AWESOME ADDITION

BOOK 2

MORE NUMBERS, MORE SMILES!

Smiles
Child Care and Preschool

This book belongs to:

_____

© 2025 SMILES PRESCHOOL. ALL RIGHTS RESERVED.

WELCOME TO THE WORLD OF MATH

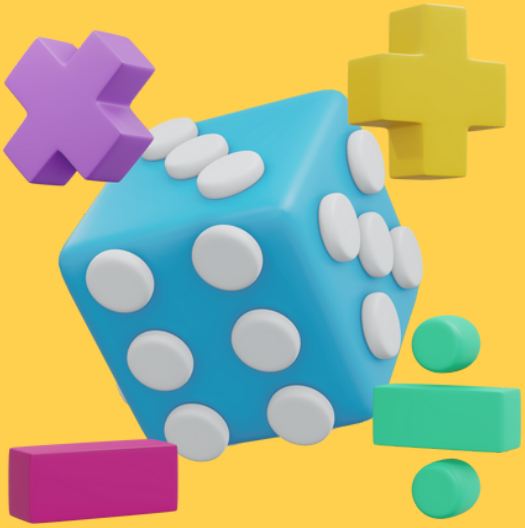

© 2025 SMILES PRESCHOOL. ALL RIGHTS RESERVED.

What is ADDITION?

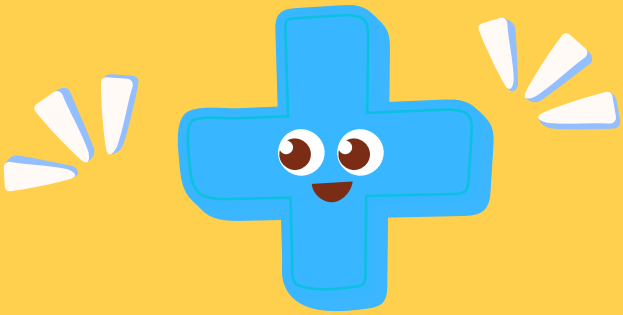

Addition means putting things together to find out how many you have in total.

Plus Sign

© 2025 SMILES PRESCHOOL. ALL RIGHTS RESERVED.

For example:

If you have 2 apples

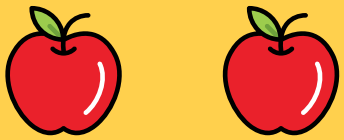

and get 1 more apple

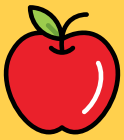

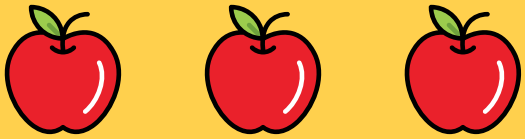

you put them together
and now you have
3 apples!

We can write it like this:

2 + 1 = 3

© 2025 SMILES PRESCHOOL. ALL RIGHTS RESERVED.

For example:

Mike has 3 toy cars.

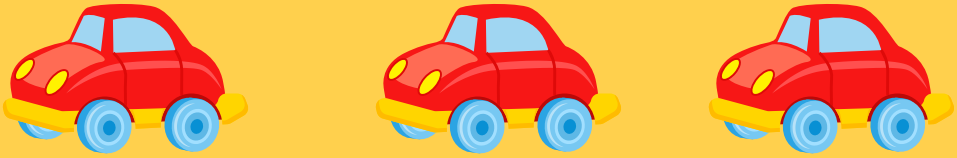

He gets 3 more.

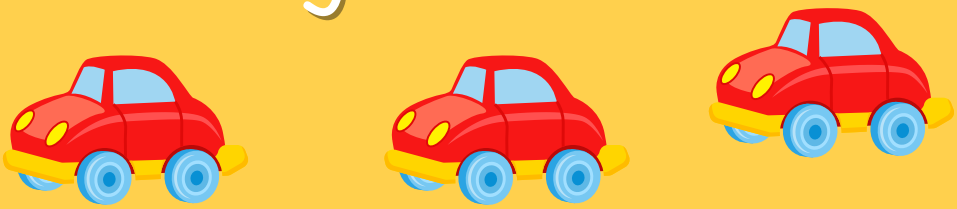

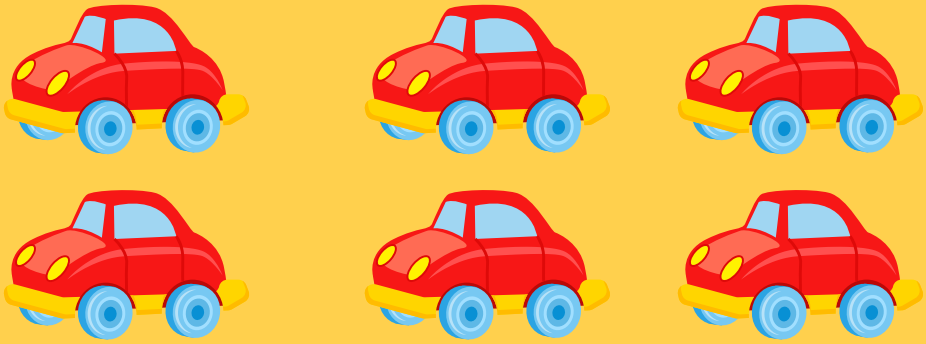

How many cars does he have now?

We can write it like this:

$$3 + 3 = 6$$

© 2025 SMILES PRESCHOOL. ALL RIGHTS RESERVED.

For example:

There are 6 cupcakes on the table.

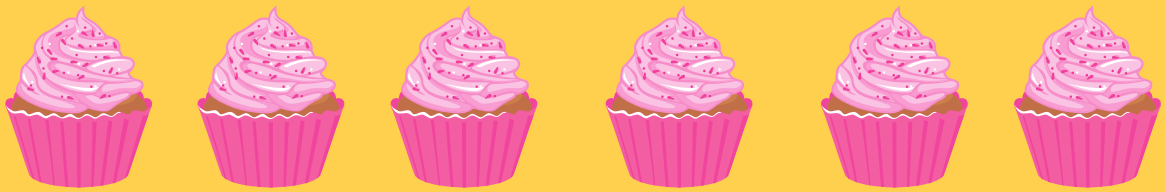

Mom brings 3 more.

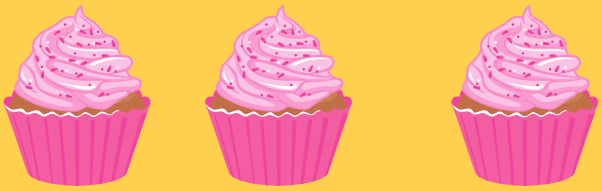

How many cupcakes are there now?

We can write it like this:

$$6 + 3 = 9$$

© 2025 SMILES PRESCHOOL. ALL RIGHTS RESERVED.

Now it's your turn!

ANSWER THIS:

Emma has 3 candies.

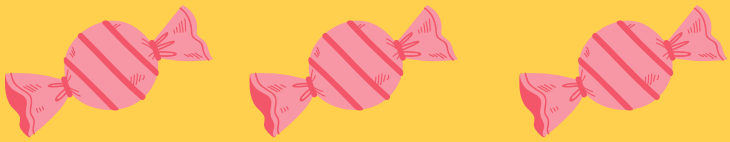

She bought 5 more candies.

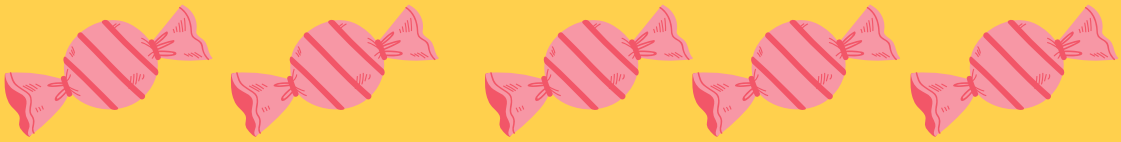

How many candies does she have now?

ADD IT!

_____ + _____ = _____

© 2025 SMILES PRESCHOOL. ALL RIGHTS RESERVED.

Here's more!

ANSWER THIS:

Maya has 7 pencils.

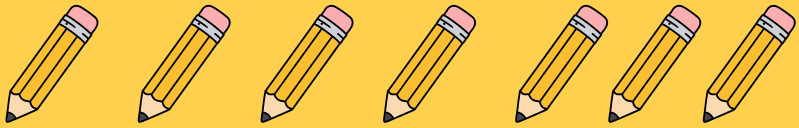

Her brother gives her 2 more.

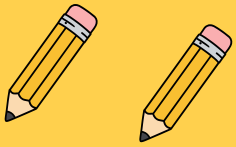

How many pencils does Maya have now?

ADD IT!

____ + ____ = ____

© 2025 SMILES PRESCHOOL. ALL RIGHTS RESERVED.

Here's more!

ANSWER THIS:

Sophie has 4 dolls.

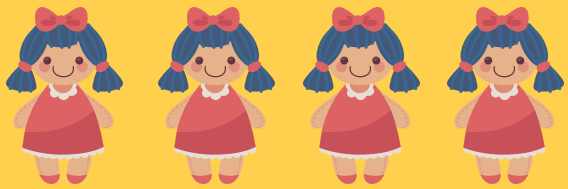

She gets 2 more for her birthday.

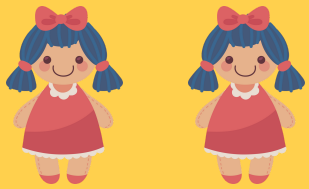

How many dolls does she have now?

ADD IT!

_____ + _____ = _____

© 2025 SMILES PRESCHOOL. ALL RIGHTS RESERVED.

Here's more!

ANSWER THIS:

Jack eats 1 banana at breakfast,

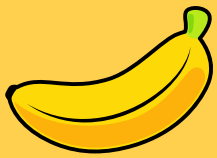

and 1 at lunch.

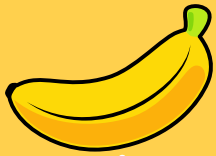

How many bananas does he eat in total?

ADD IT!

_____ + _____ = _____

© 2025 SMILES PRESCHOOL. ALL RIGHTS RESERVED.

Here's more!

ANSWER THIS:

Noah reads 3 books on Monday,

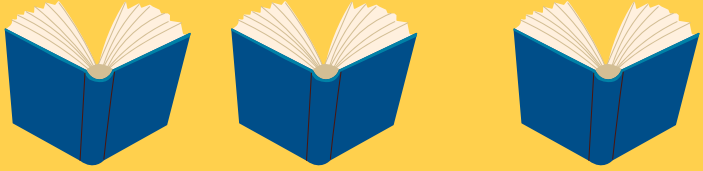

and 4 books on Tuesday.

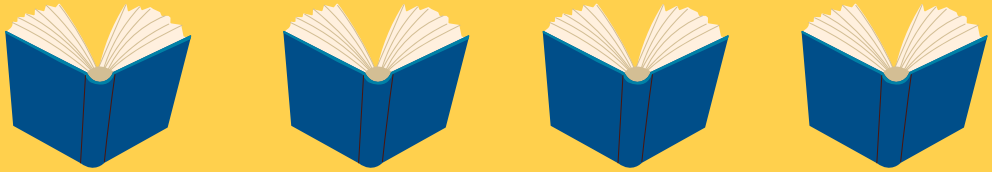

How many books did he read in total?

ADD IT!

_____ + _____ = _____

© 2025 SMILES PRESCHOOL. ALL RIGHTS RESERVED.

Here's more!

ANSWER THIS:

Anna sees 8 butterflies in the garden.

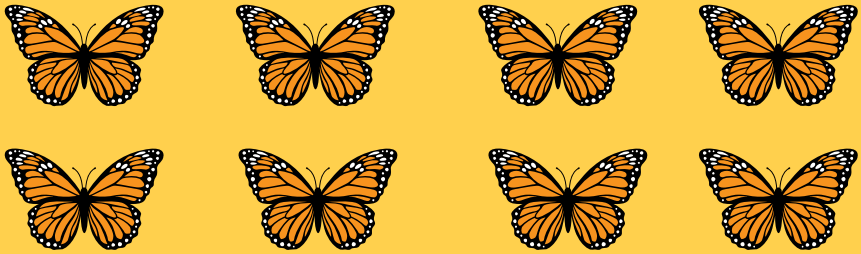

Then she sees 2 more.

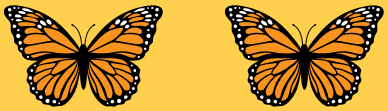

How many butterflies did she see?

ADD IT!

____ + ____ = ____

© 2025 SMILES PRESCHOOL. ALL RIGHTS RESERVED.

Here's more!

ANSWER THIS:

There are 2 fish in the pond.

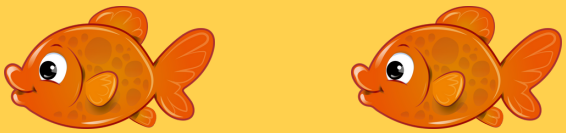

2 more swim in.

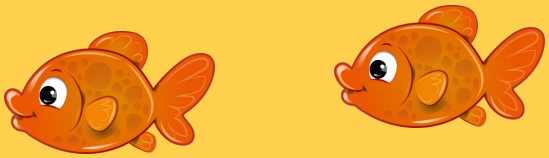

How many fish are there now?

ADD IT!

_____ + _____ = _____

© 2025 SMILES PRESCHOOL. ALL RIGHTS RESERVED.

Here's more!

ANSWER THIS:

There are 2 frogs on a log.

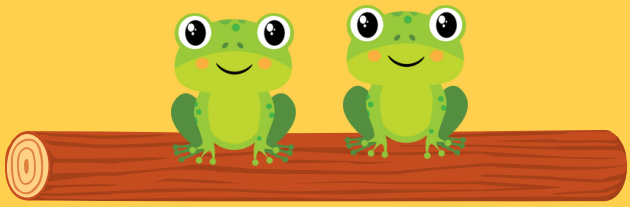

Then 5 more frogs hop on.

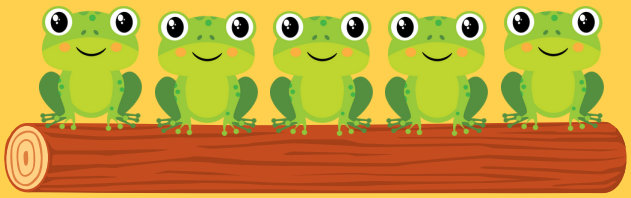

How many frogs are there in total?

ADD IT!

_____ + _____ = _____

© 2025 SMILES PRESCHOOL. ALL RIGHTS RESERVED.

Here's more!

ANSWER THIS:

Ben has 8 marbles.

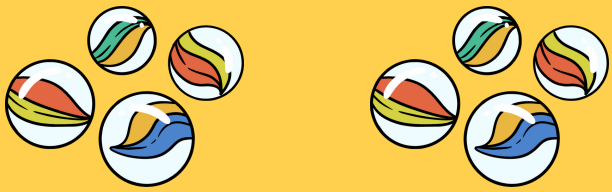

He wins 3 more in a game.

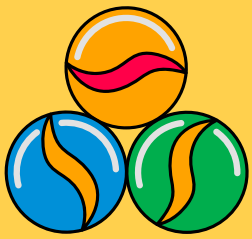

How many marbles does Ben have now?

ADD IT!

_____ + _____ = _____

© 2025 SMILES PRESCHOOL. ALL RIGHTS RESERVED.

Here's more!

ANSWER THIS:

Lily picks 7 flowers.

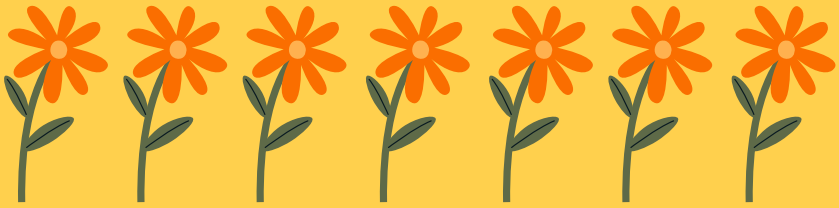

She picks 7 more.

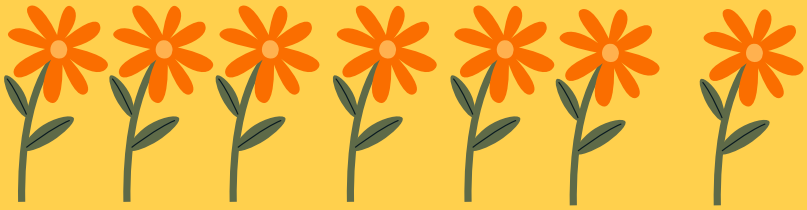

How many flowers does she have?

ADD IT!

_____ + _____ = _____

© 2025 SMILES PRESCHOOL. ALL RIGHTS RESERVED.

Awesome work! Ready for more fun with numbers?

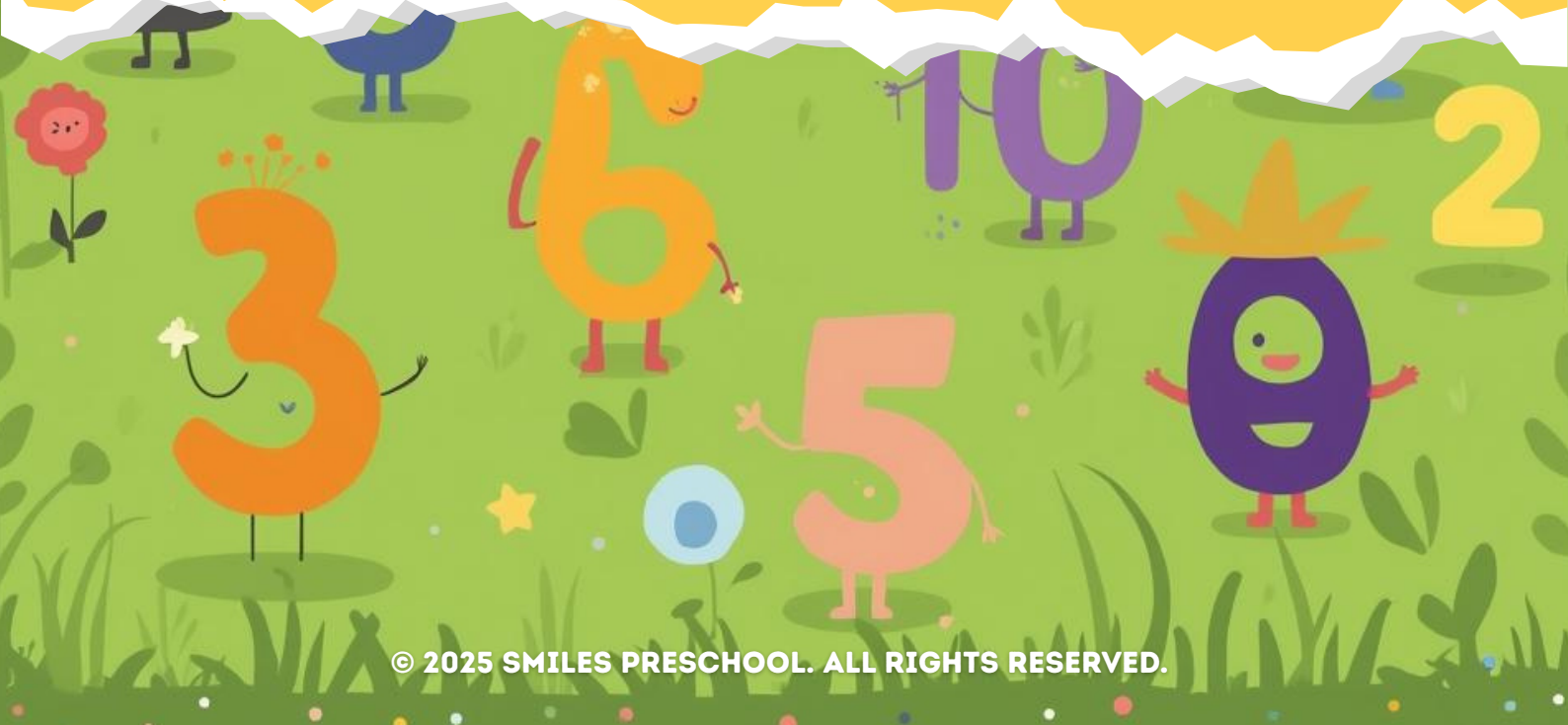

© 2025 SMILES PRESCHOOL. ALL RIGHTS RESERVED.

LET'S ADD UP MORE FUN NUMBERS!

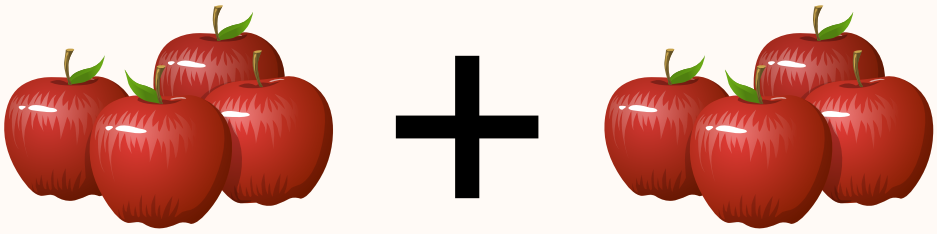 + = 8

APPLES

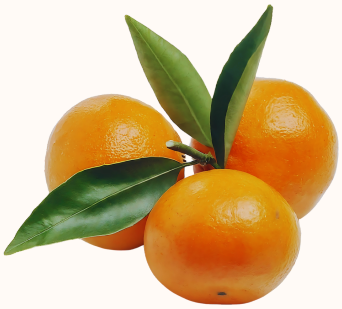 + 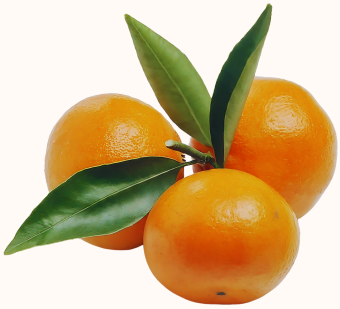 = 6

oranges

© 2025 SMILES PRESCHOOL. ALL RIGHTS RESERVED.

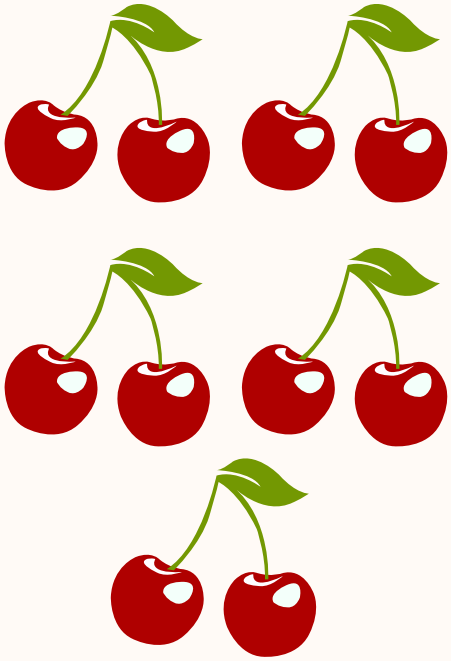

+

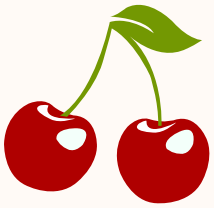

= ☐

CHERRIES

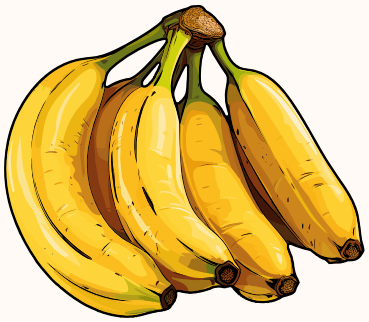

+

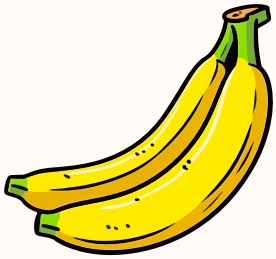

= ☐

BANANAS

© 2025 SMILES PRESCHOOL. ALL RIGHTS RESERVED.

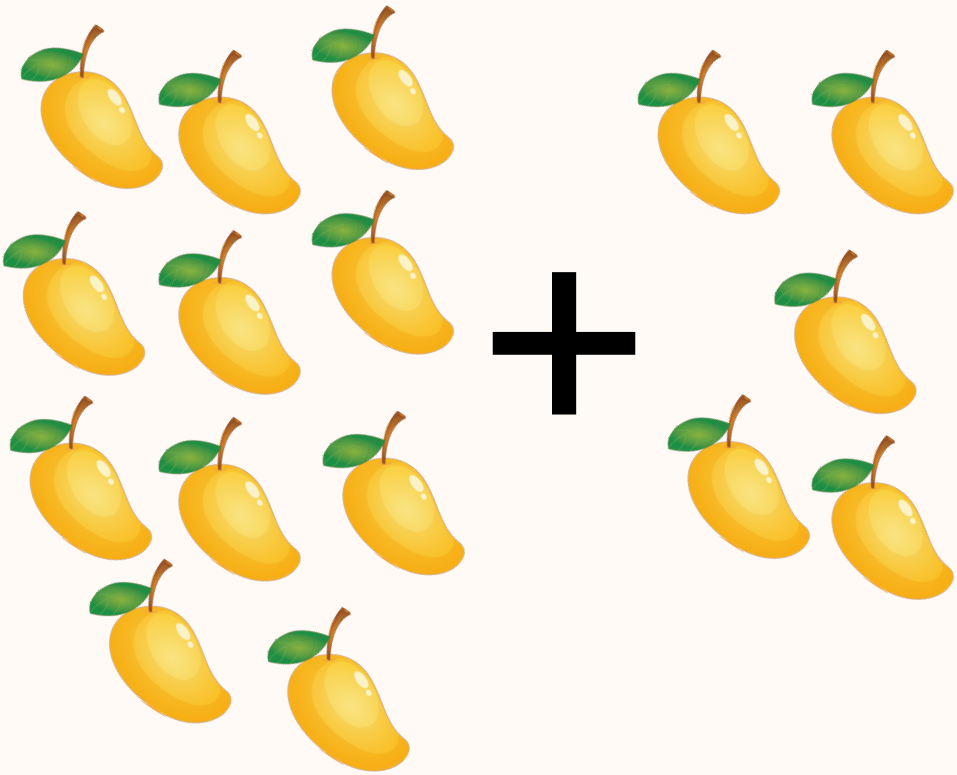

+ = ☐

MANGOES

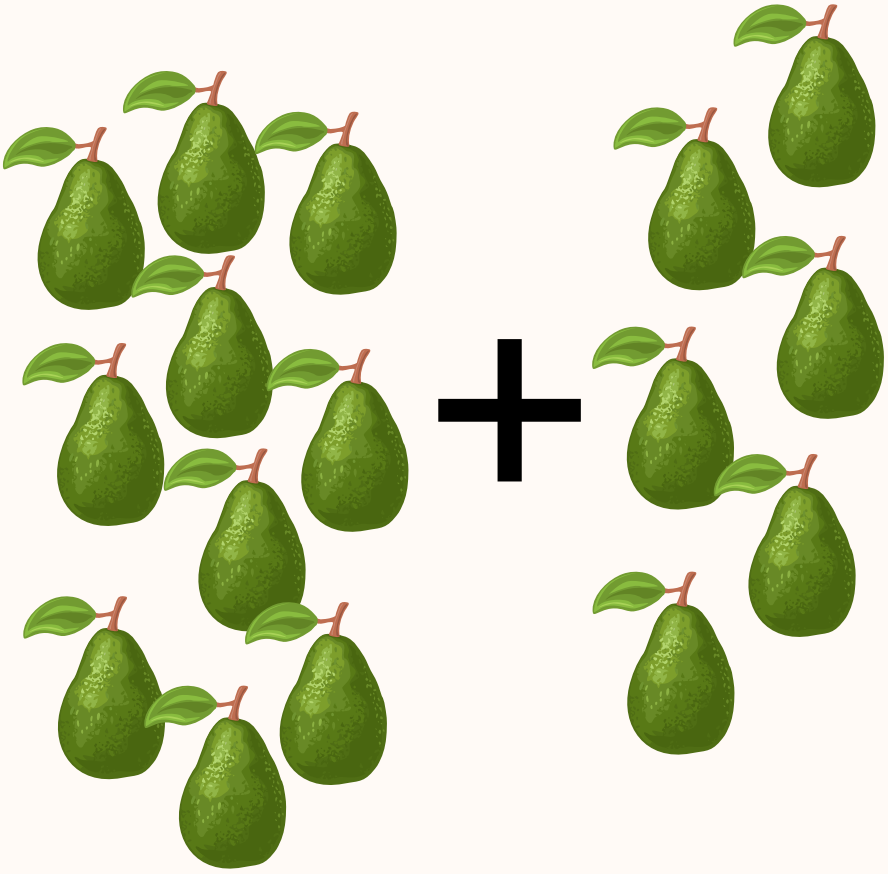

+ = ☐

AVOCADOS

© 2025 SMILES PRESCHOOL. ALL RIGHTS RESERVED.

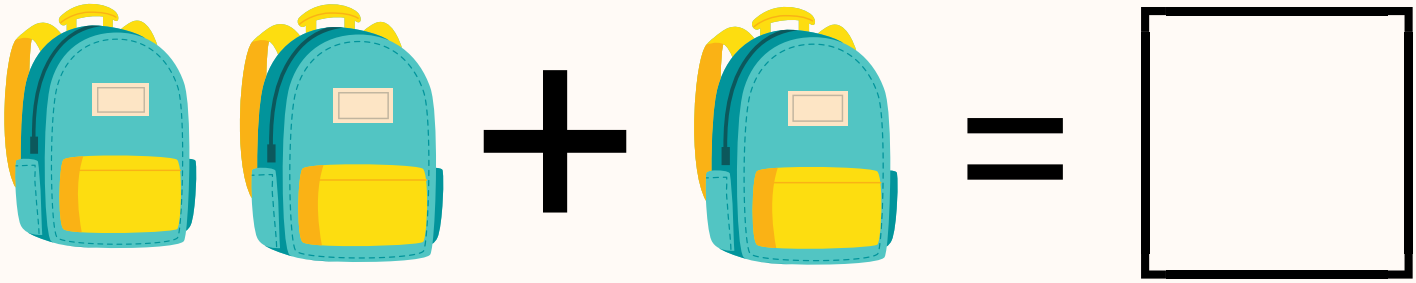

BAGS

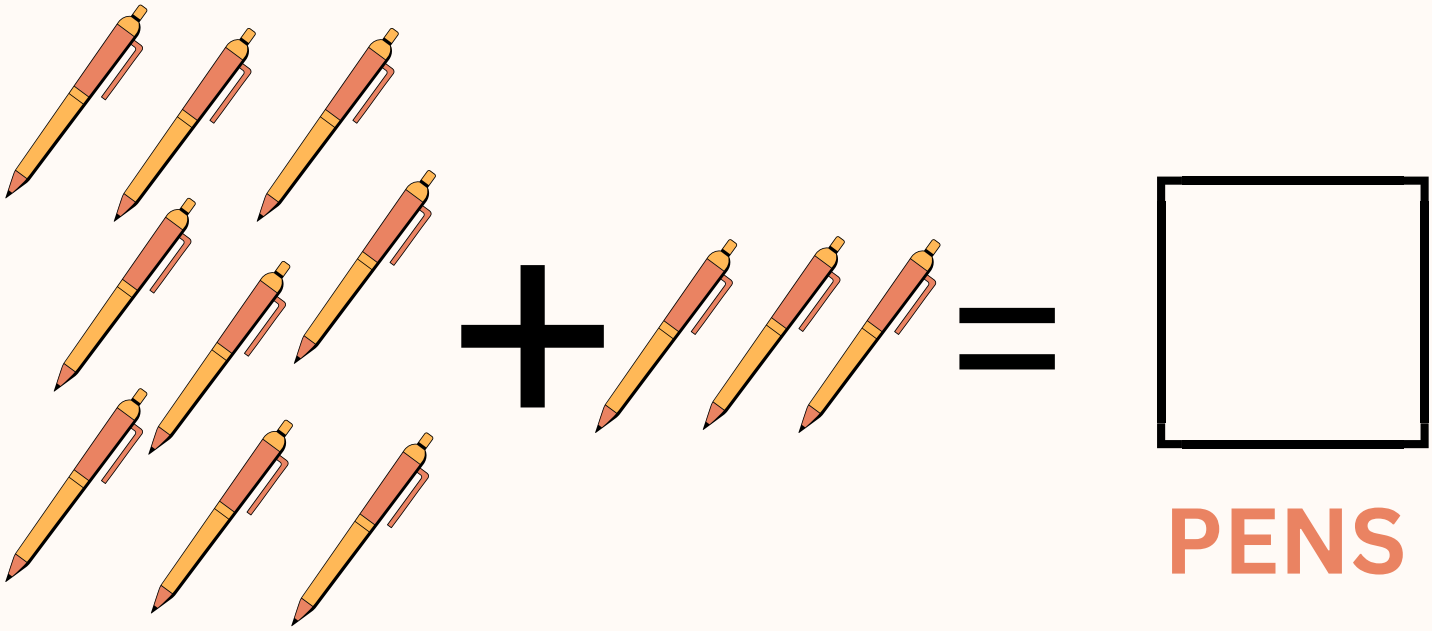

PENS

© 2025 SMILES PRESCHOOL. ALL RIGHTS RESERVED.

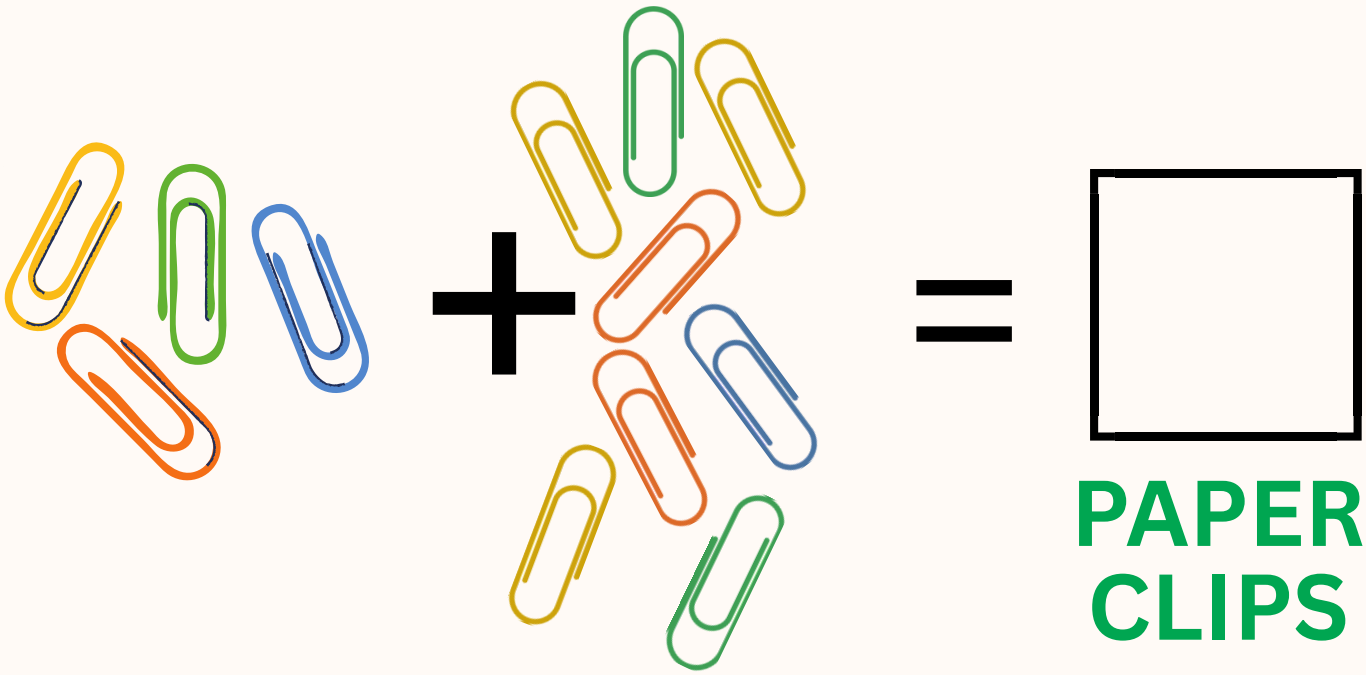

PAPER CLIPS

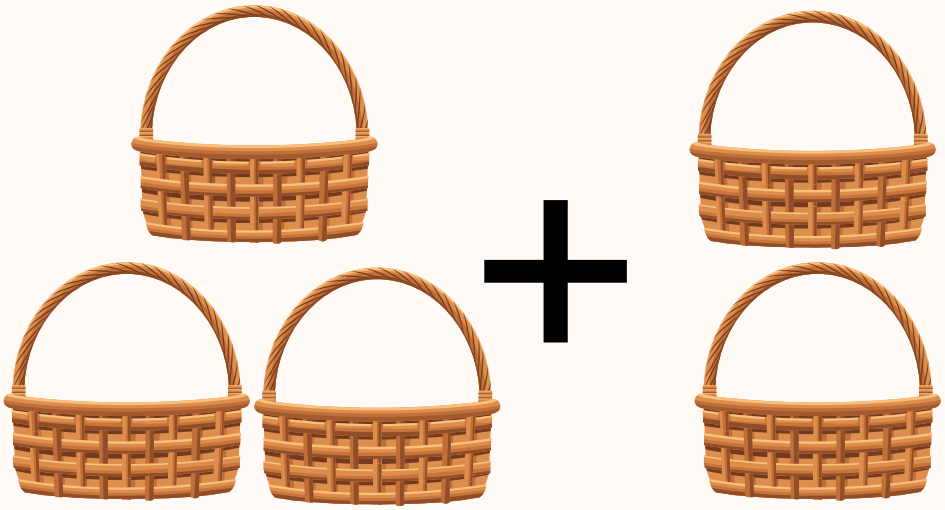

BASKETS

© 2025 SMILES PRESCHOOL. ALL RIGHTS RESERVED.

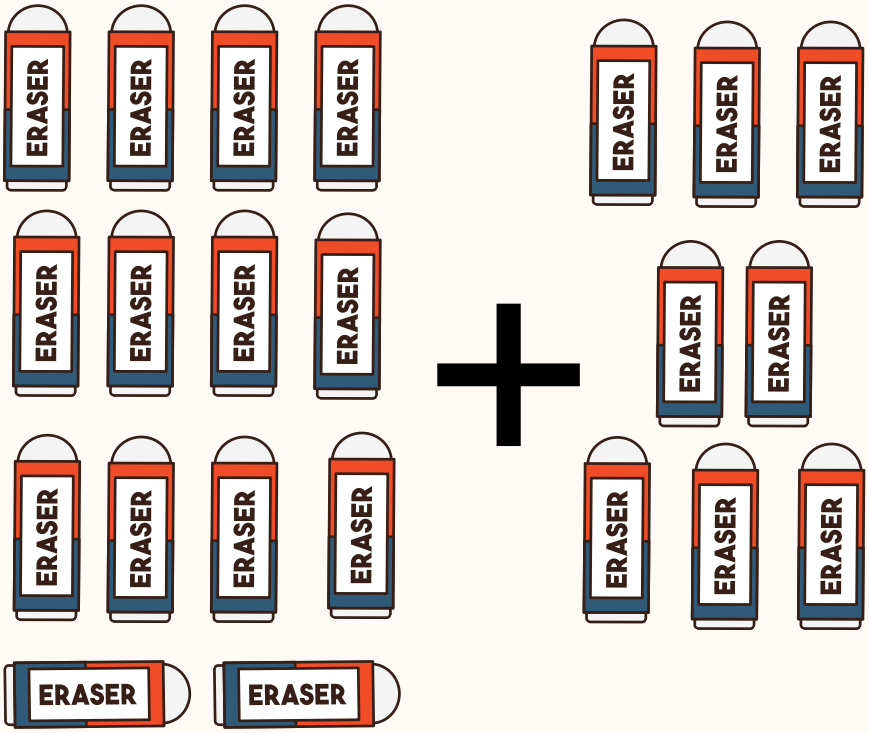

= ☐

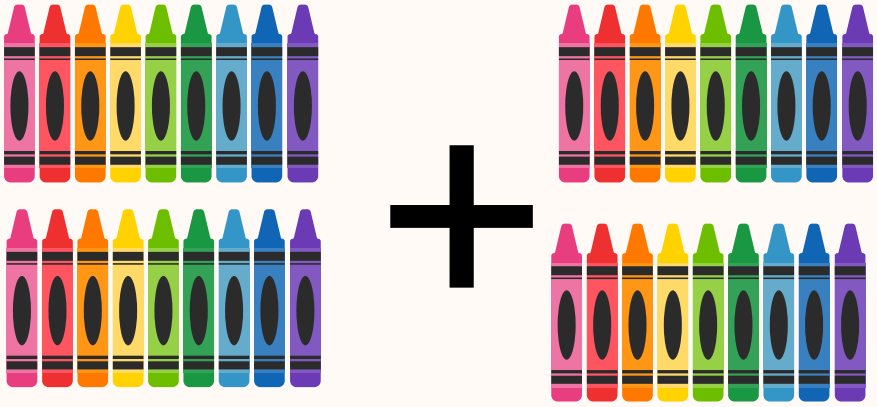

ERASERS

= ☐

CRAYONS

© 2025 SMILES PRESCHOOL. ALL RIGHTS RESERVED.

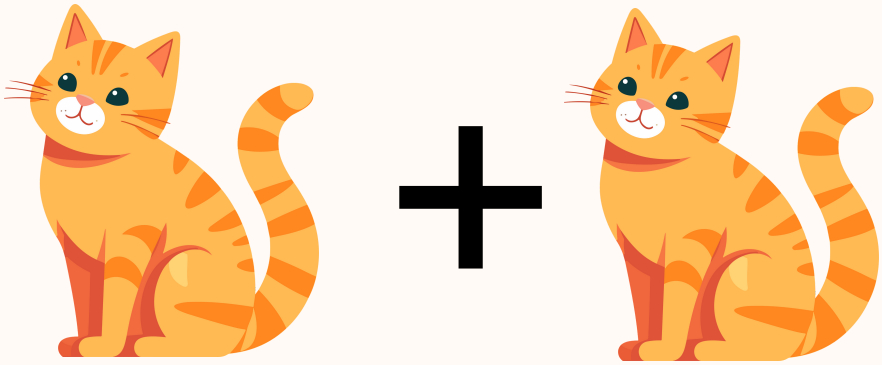

CATS

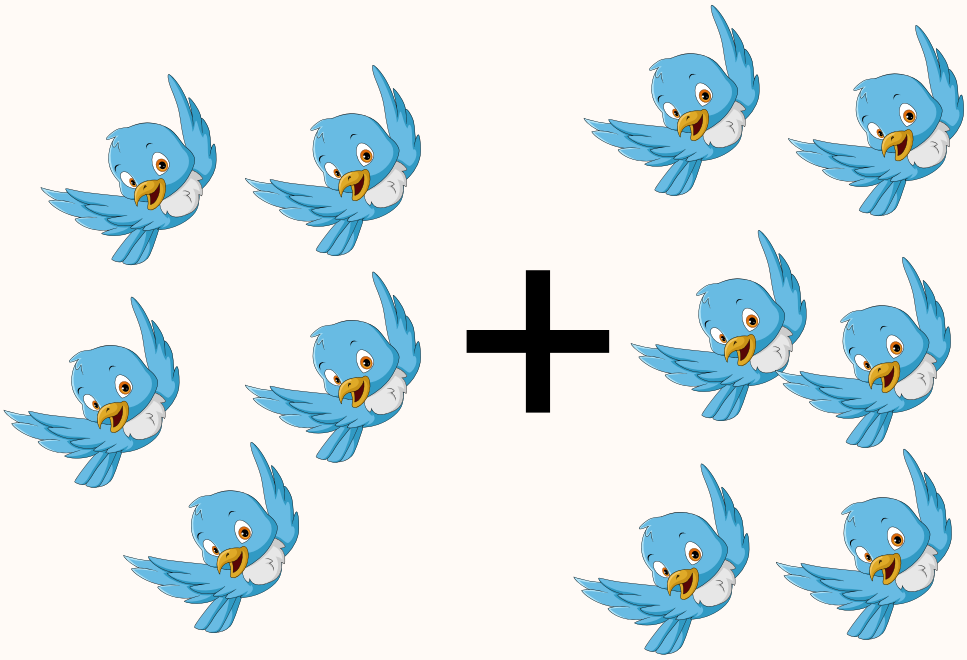

BIRDS

© 2025 SMILES PRESCHOOL. ALL RIGHTS RESERVED.

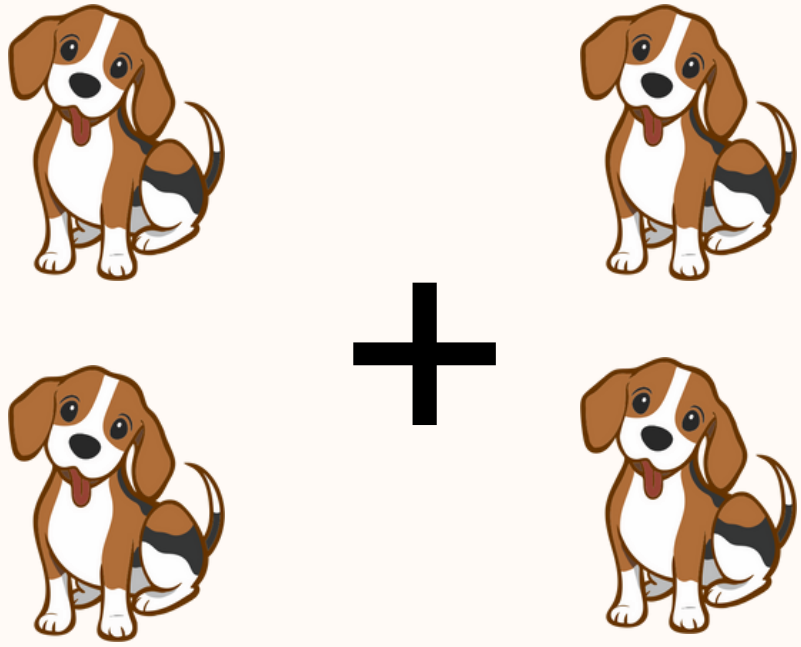

+ = ☐

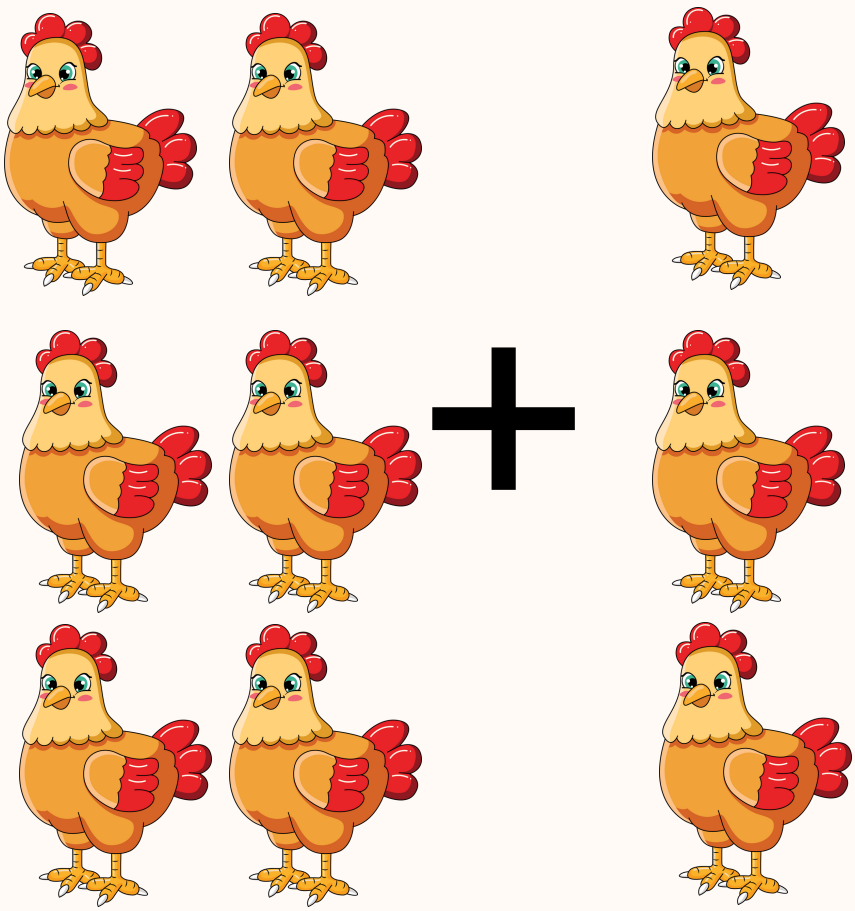

DOGS

+ = ☐

BANANAS

© 2025 SMILES PRESCHOOL. ALL RIGHTS RESERVED.

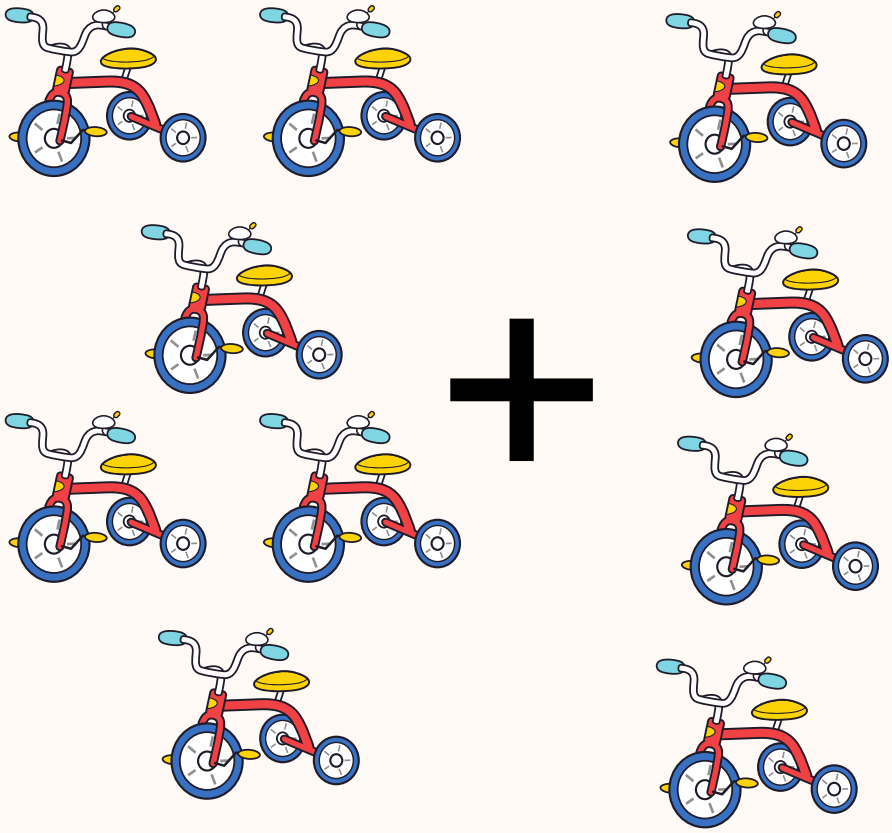

+ = ☐

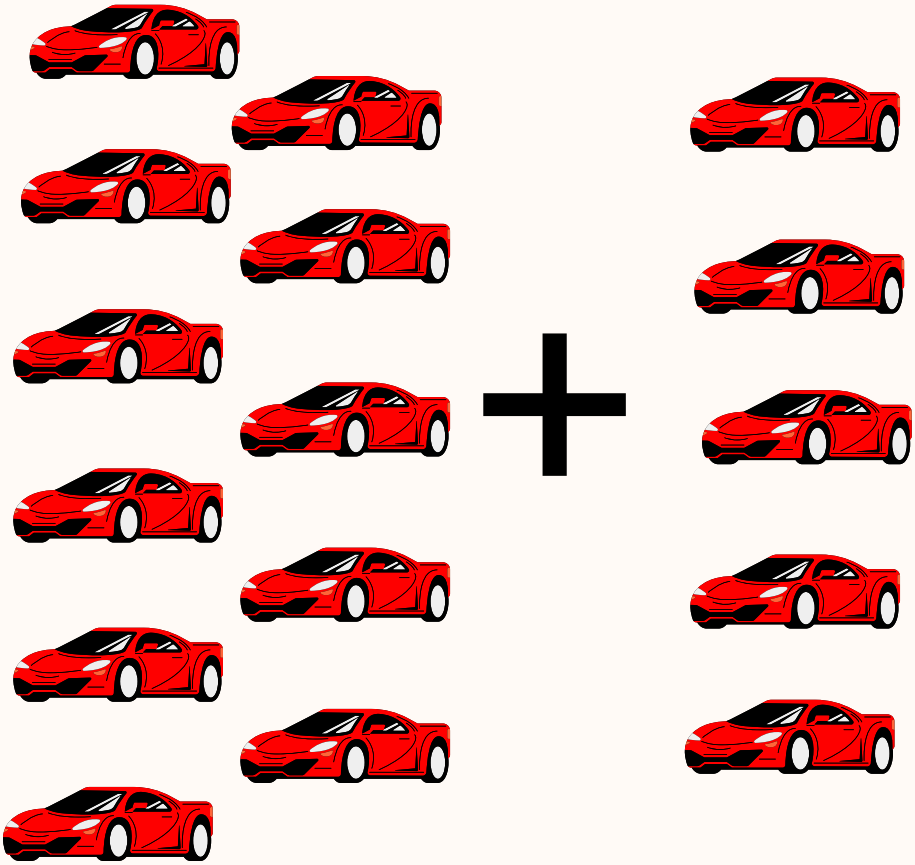

BICYCLES

+ = ☐

CARS

© 2025 SMILES PRESCHOOL. ALL RIGHTS RESERVED.

Let's keep adding and having fun!

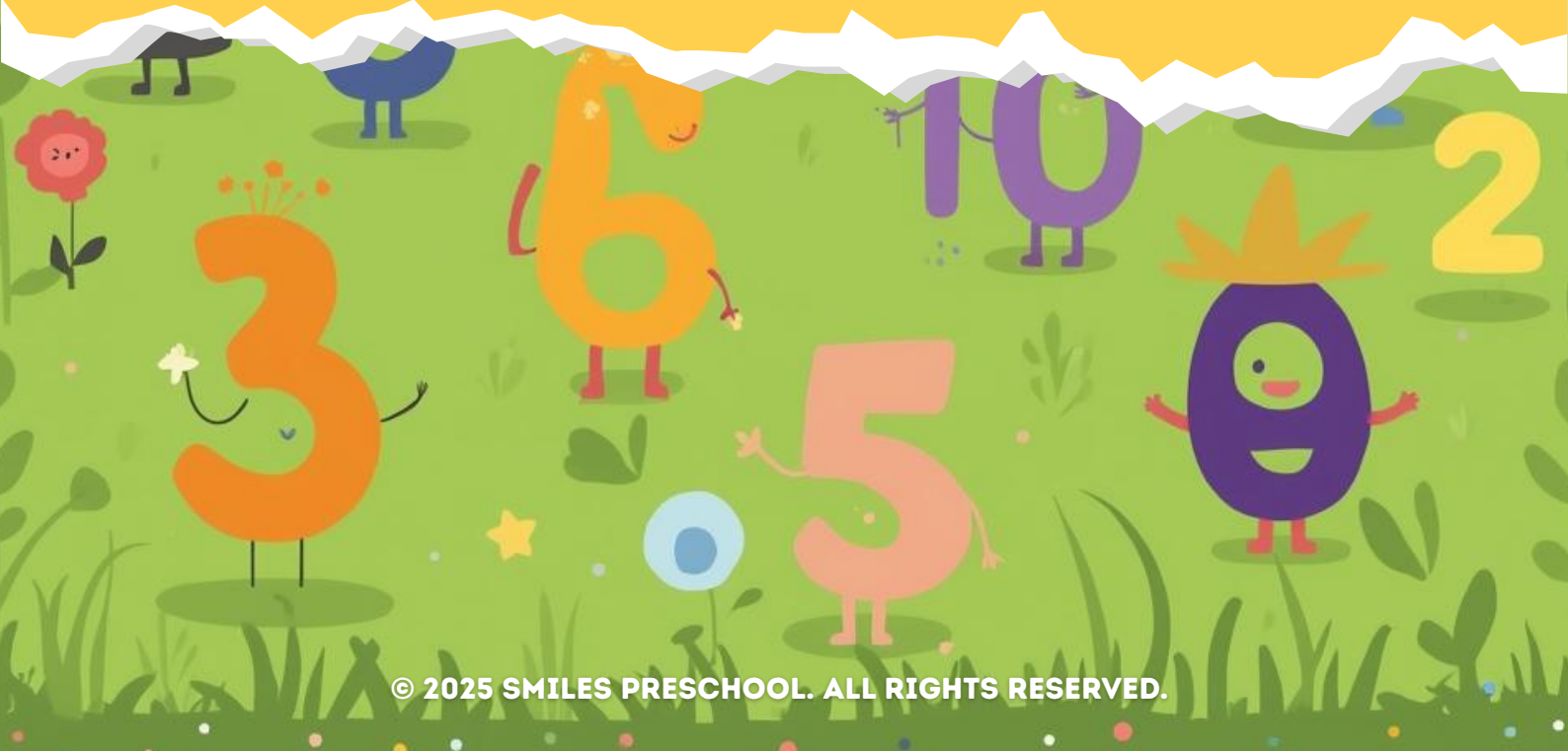

© 2025 SMILES PRESCHOOL. ALL RIGHTS RESERVED.

Let's fill in the missing number! Can you write the right one?

1. $\boxed{4} + 5 = 9$

2. $4 + \boxed{} = 10$

3. $\boxed{} + 7 = 15$

© 2025 SMILES PRESCHOOL. ALL RIGHTS RESERVED.

4. 6 + 3 = ☐

5. 2 + ☐ = 8

6. ☐ + 1 = 6

7. 9 + ☐ = 14

8. ☐ + 0 = 7

© 2025 SMILES PRESCHOOL. ALL RIGHTS RESERVED.

9. 3 + 6 = ☐

10. ☐ + 8 = 16

11. 5 + ☐ = 11

12. ☐ + 4 = 12

13. 7 + 2 = ☐

© 2025 SMILES PRESCHOOL. ALL RIGHTS RESERVED.

14. ☐ + 9 = 13

15. 1 + ☐ = 5

16. ☐ + 3 = 9

17. 0 + ☐ = 9

18. ☐ + 6 = 13

© 2025 SMILES PRESCHOOL. ALL RIGHTS RESERVED.

19. 8 + ☐ = 17

20. ☐ + 2 = 12

21. ☐ + 5 = 10

22. 10 + 2 = ☐

23. 8 + ☐ = 20

© 2025 SMILES PRESCHOOL. ALL RIGHTS RESERVED.

Hold on tight – our addition adventure isn't over yet!

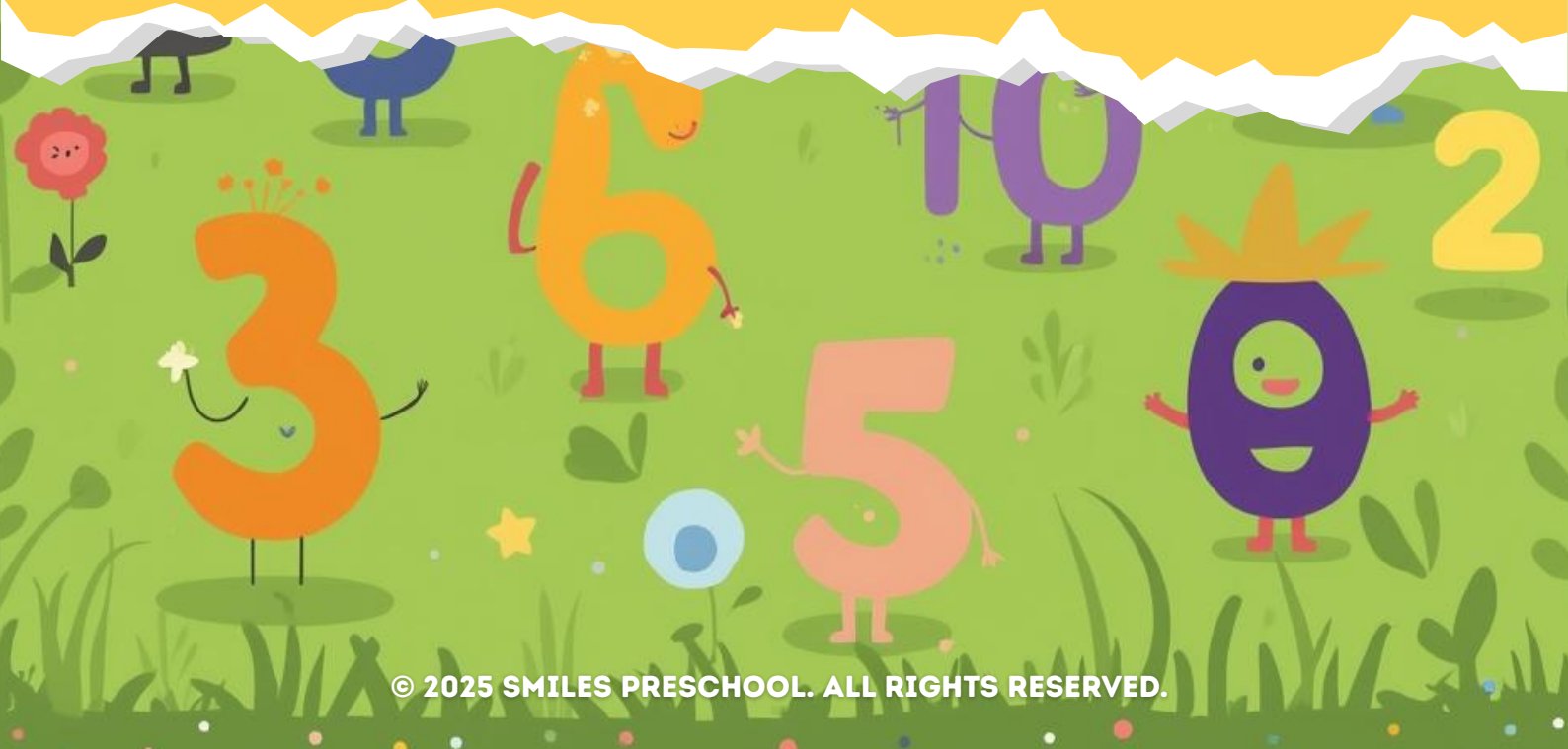

© 2025 SMILES PRESCHOOL. ALL RIGHTS RESERVED.

Pick the right answer and color it with any color you want!

10 + 9 =

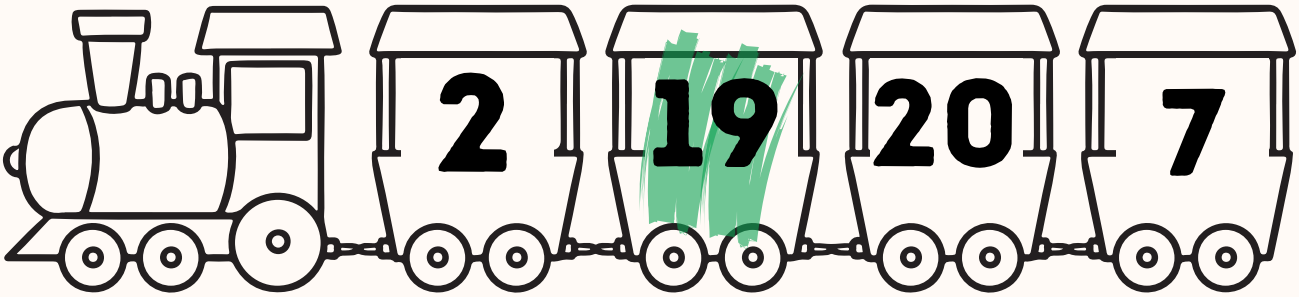

© 2025 SMILES PRESCHOOL. ALL RIGHTS RESERVED.

2 + 2 =

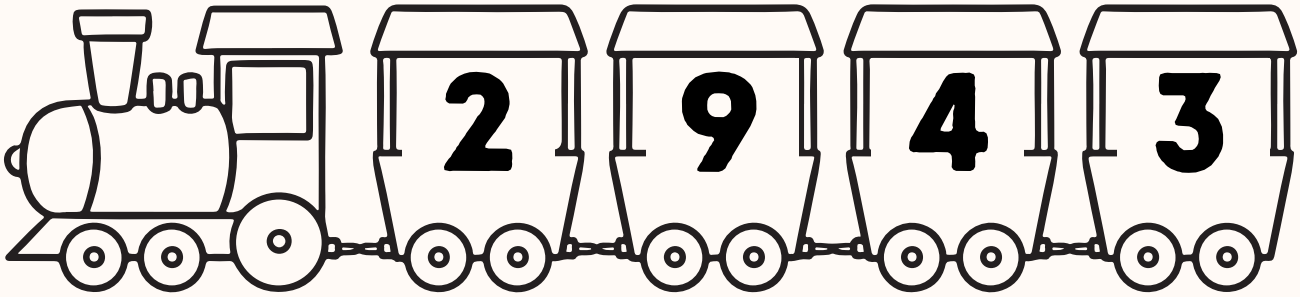

8 + 2 =

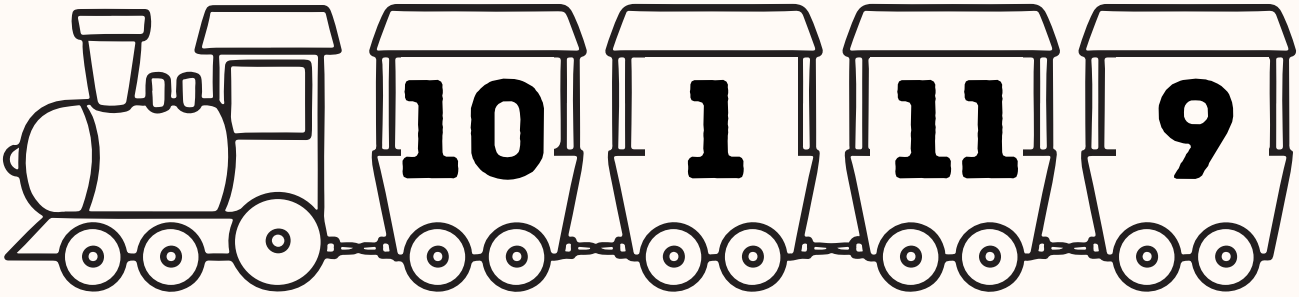

© 2025 SMILES PRESCHOOL. ALL RIGHTS RESERVED.

13 + 1 =

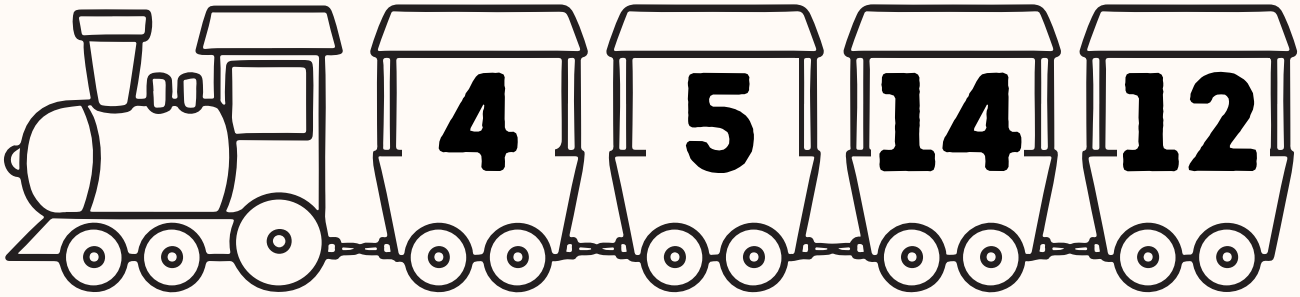

0 + 3 =

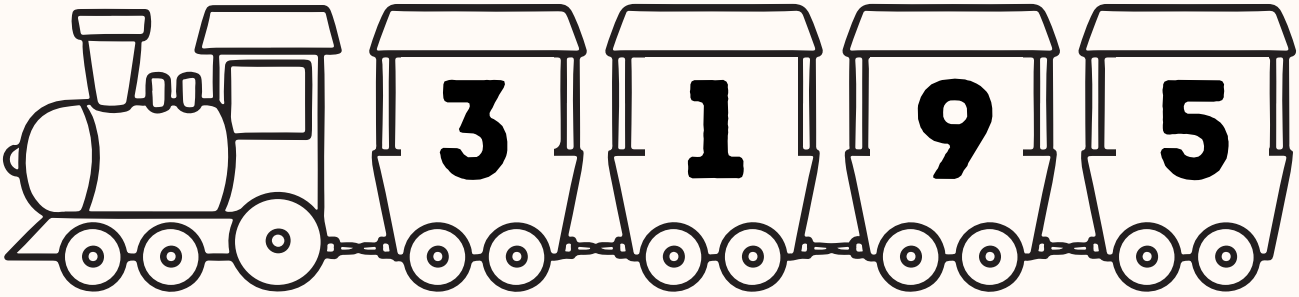

© 2025 SMILES PRESCHOOL. ALL RIGHTS RESERVED.

4 + 4 =

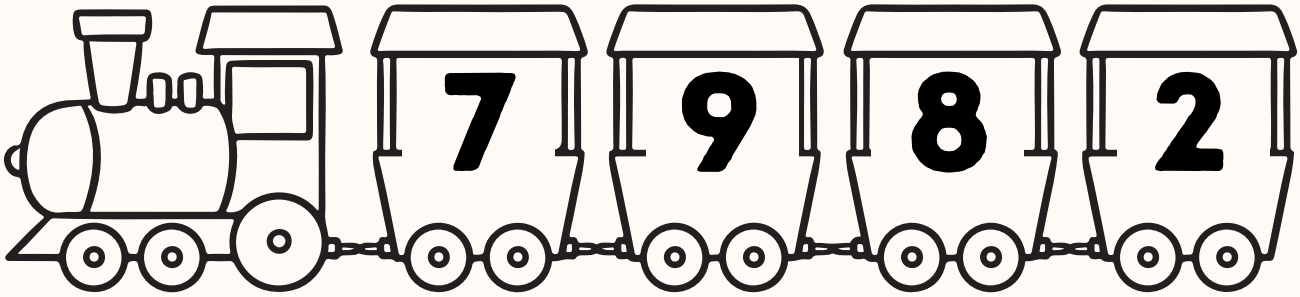

9 + 9 =

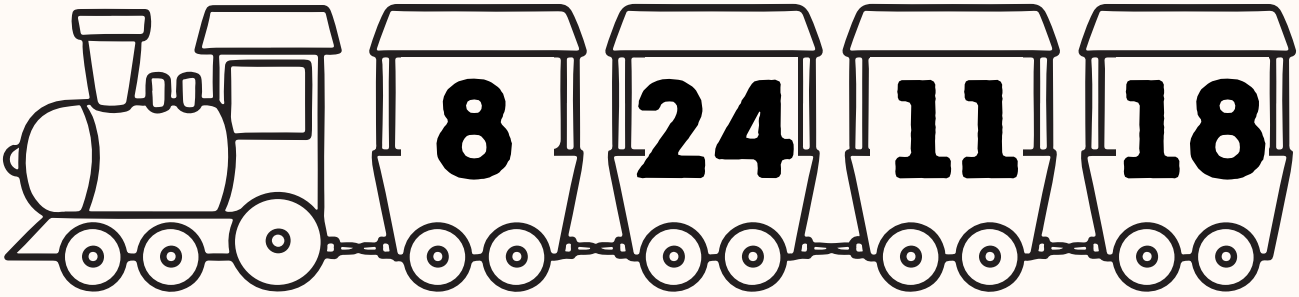

© 2025 SMILES PRESCHOOL. ALL RIGHTS RESERVED.

9 + 8 =

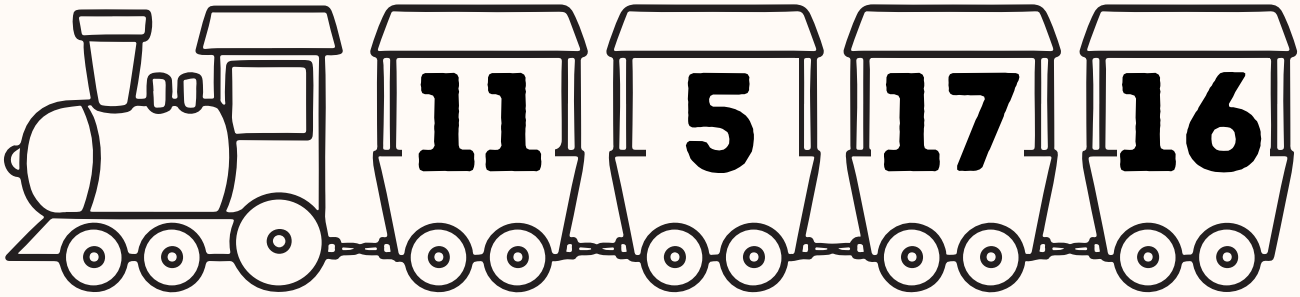

4 + 11 =

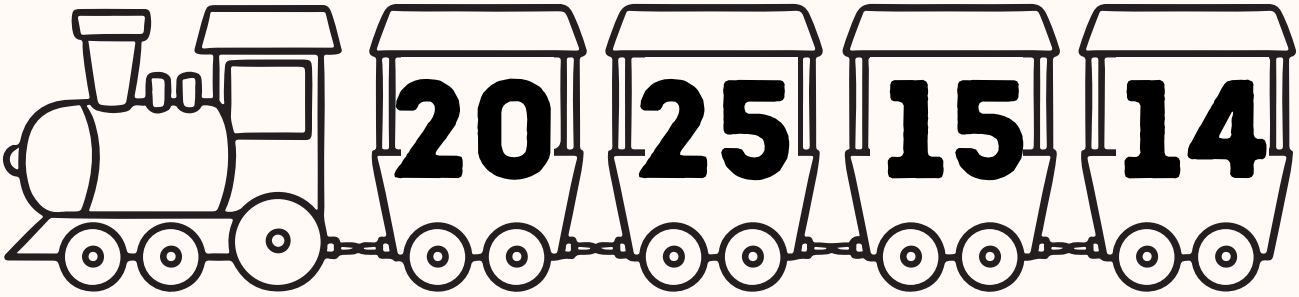

© 2025 SMILES PRESCHOOL. ALL RIGHTS RESERVED.

12 + 8 =

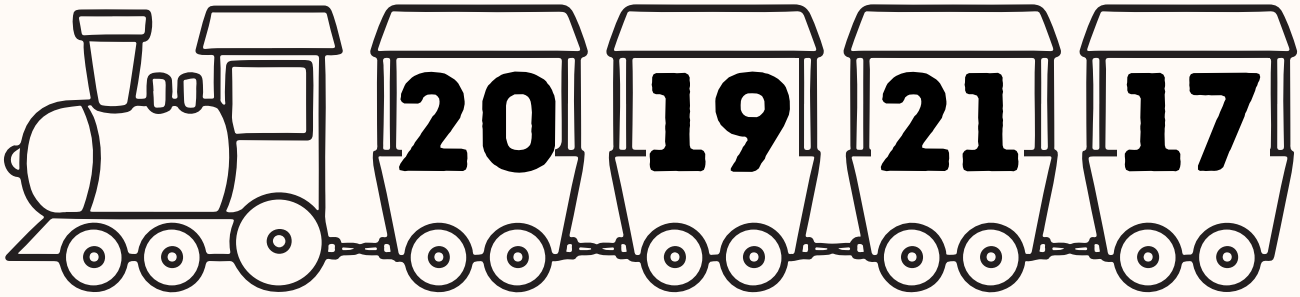

11 + 11 =

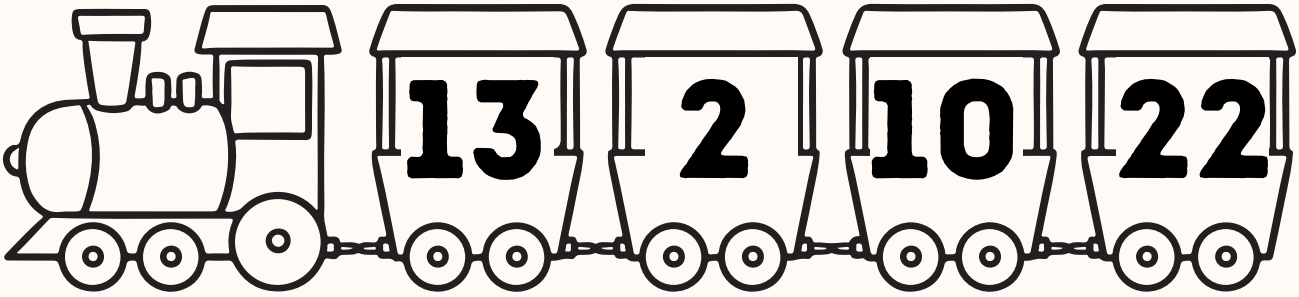

© 2025 SMILES PRESCHOOL. ALL RIGHTS RESERVED.

3 + 11 =

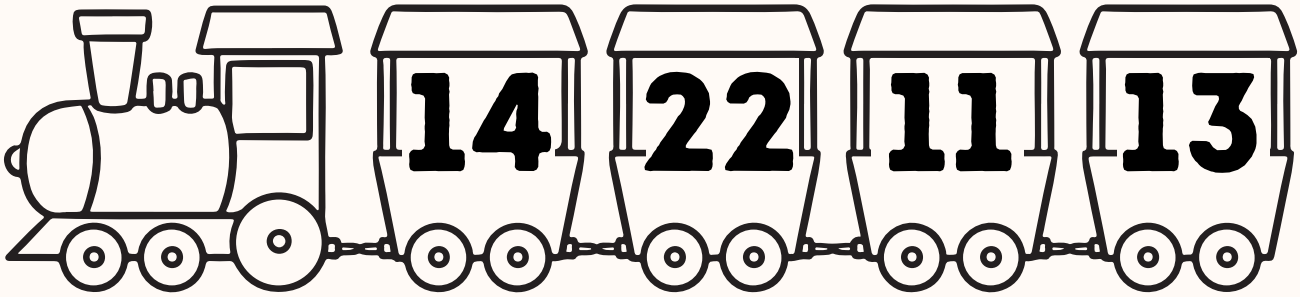

9 + 7 =

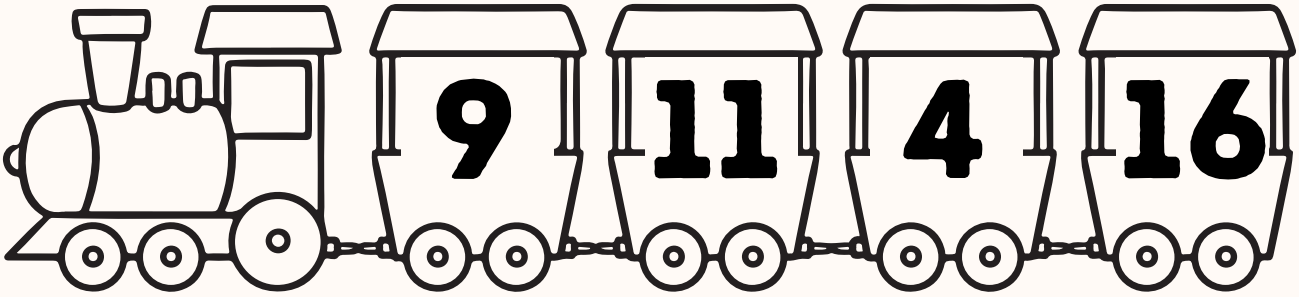

© 2025 SMILES PRESCHOOL. ALL RIGHTS RESERVED.

2 + 20 =

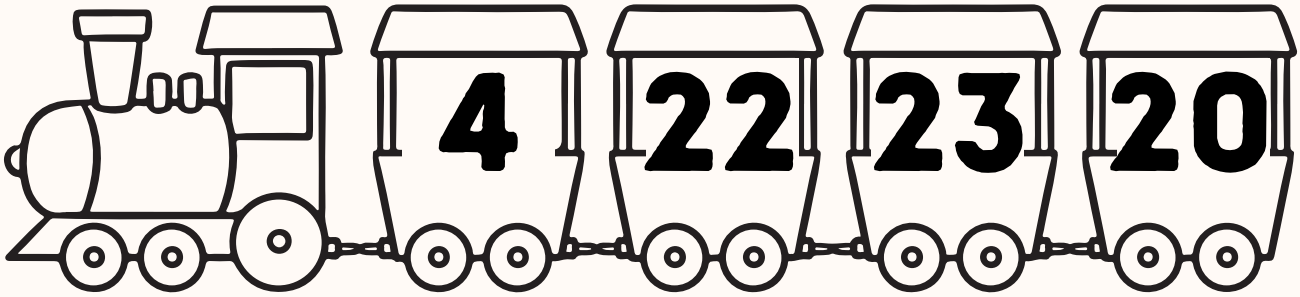

6 + 1 =

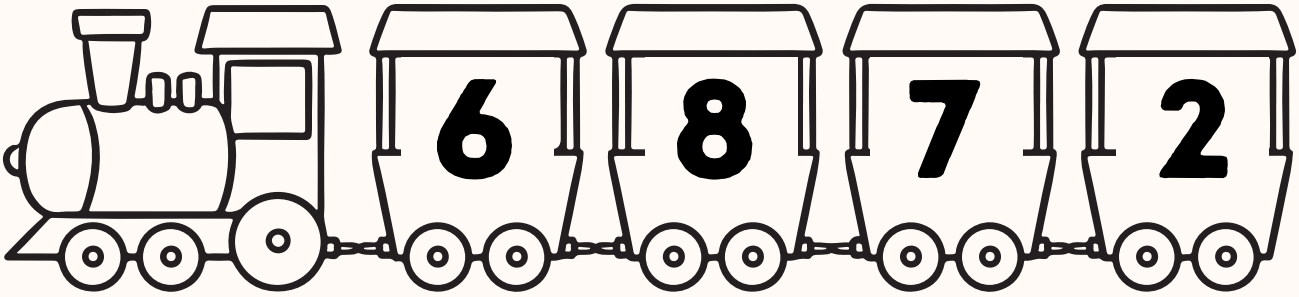

© 2025 SMILES PRESCHOOL. ALL RIGHTS RESERVED.

14 + 4 =

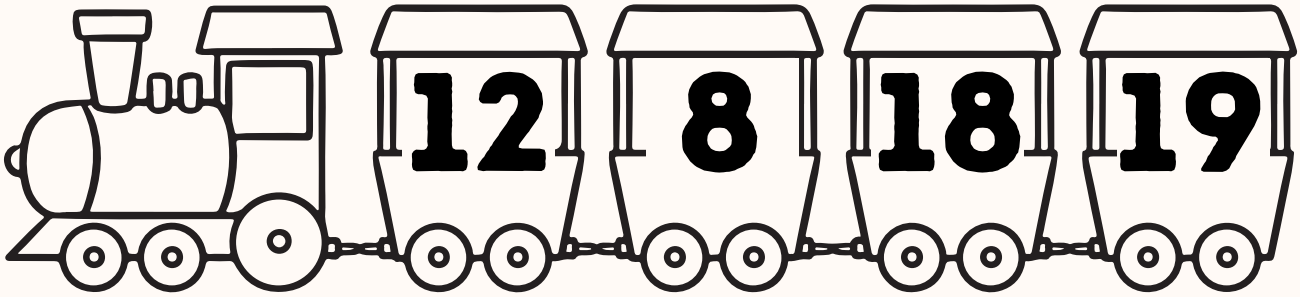

9 + 17 =

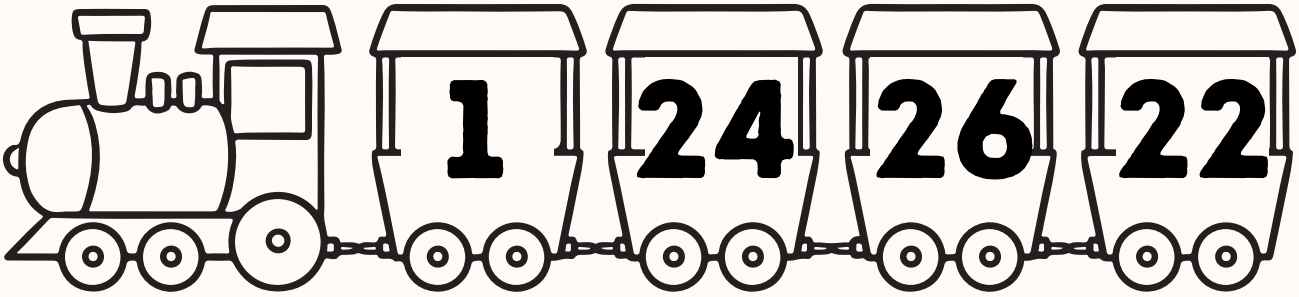

© 2025 SMILES PRESCHOOL. ALL RIGHTS RESERVED.

20 + 10 =

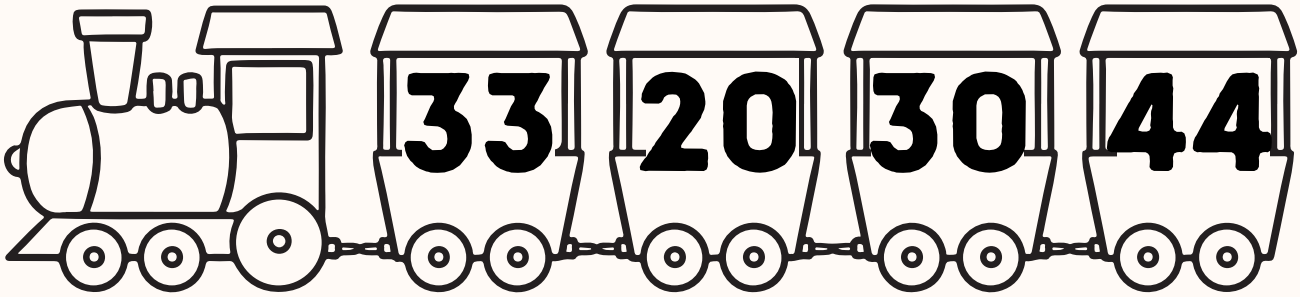

28 + 1 =

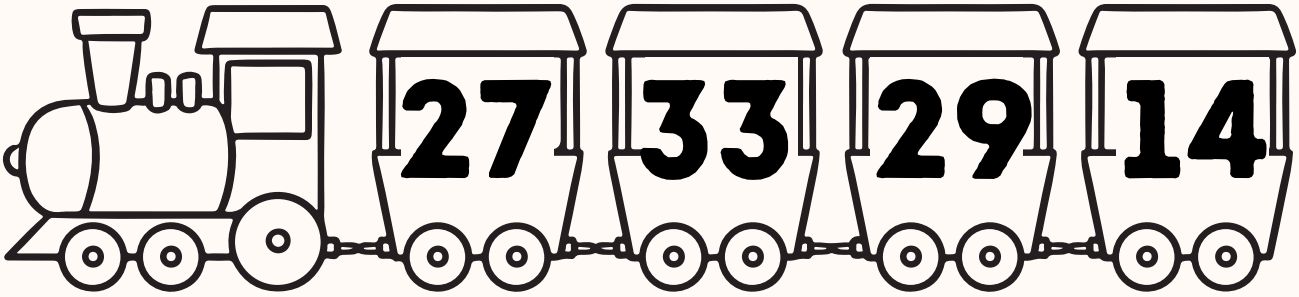

© 2025 SMILES PRESCHOOL. ALL RIGHTS RESERVED.

15 + 23 =

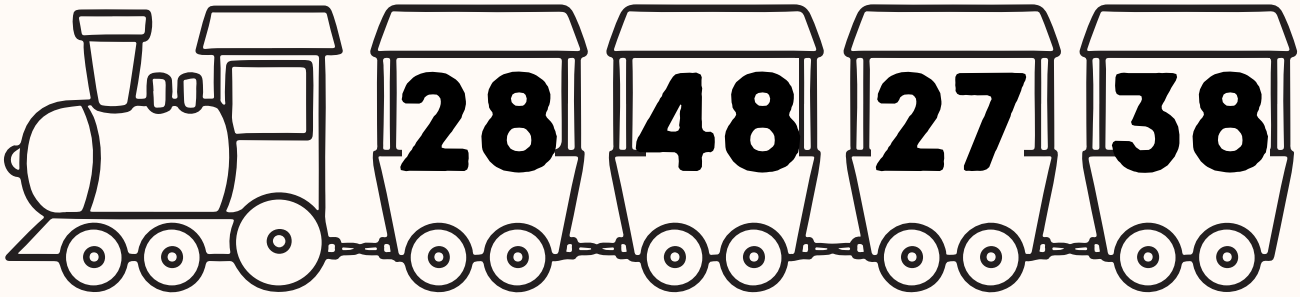

17 + 18 =

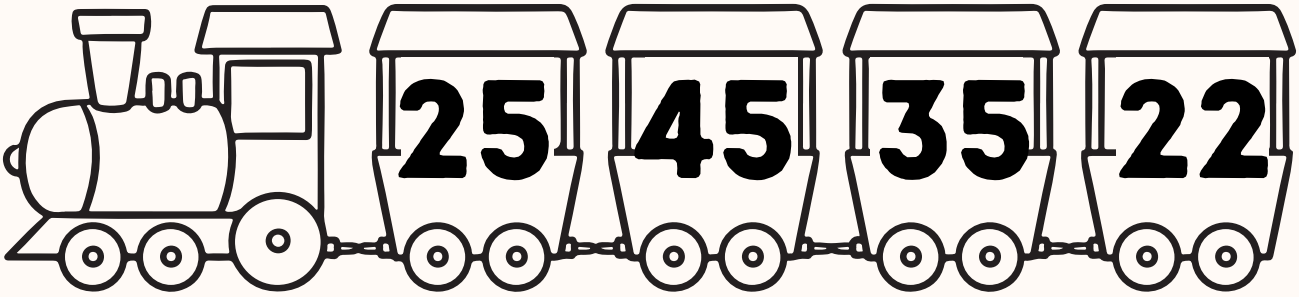

© 2025 SMILES PRESCHOOL. ALL RIGHTS RESERVED.

23 + 23 =

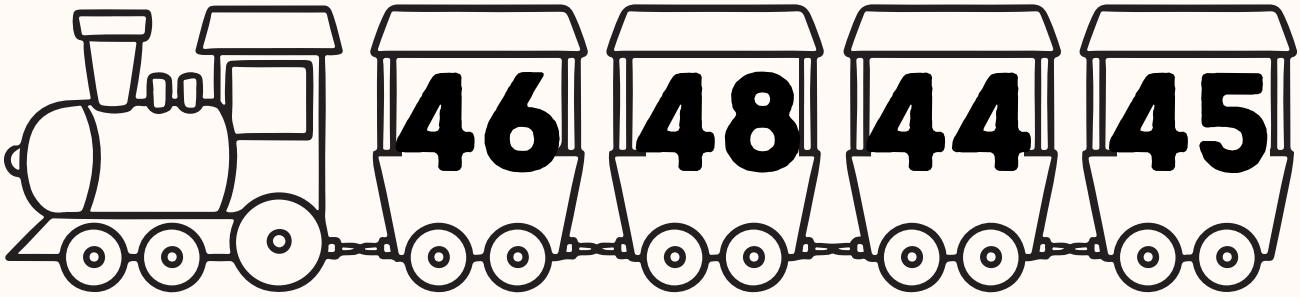

4 + 28=

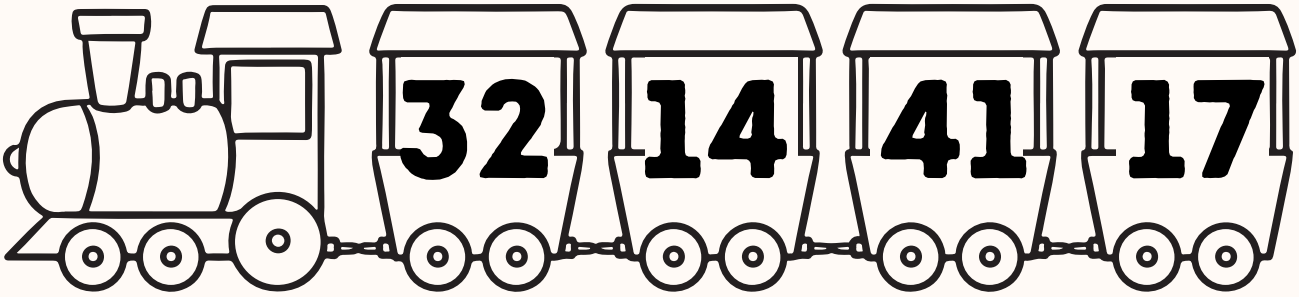

© 2025 SMILES PRESCHOOL. ALL RIGHTS RESERVED.

23 + 23 =

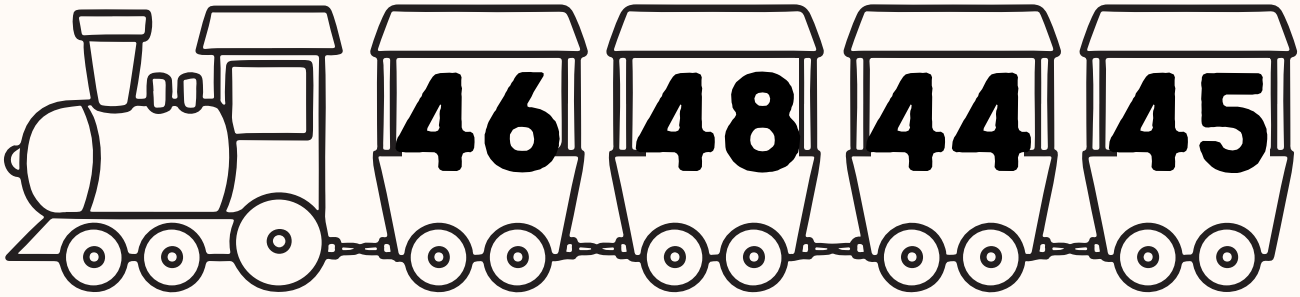

13 + 14=

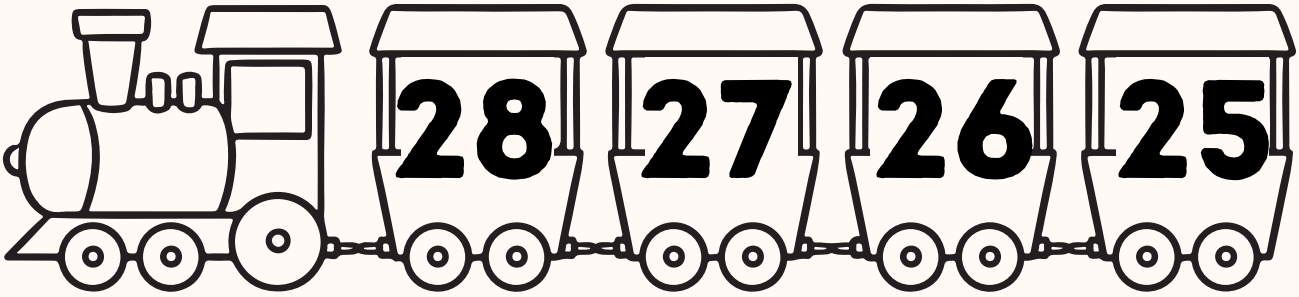

© 2025 SMILES PRESCHOOL. ALL RIGHTS RESERVED.

43 + 10 =

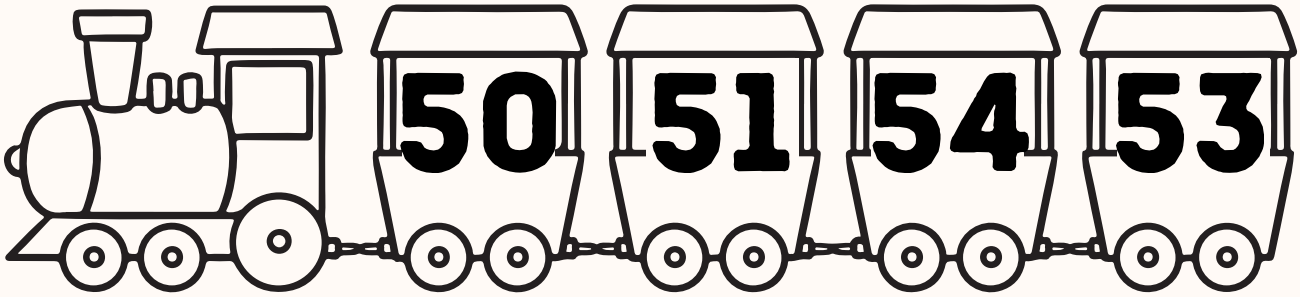

37 + 7 =

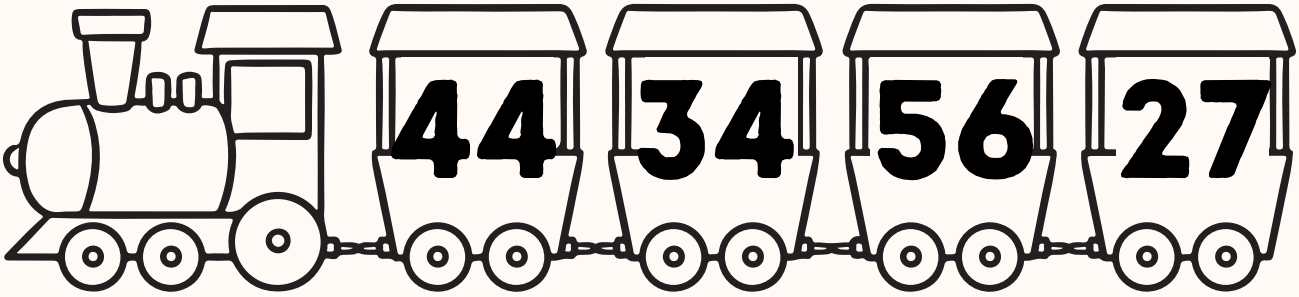

© 2025 SMILES PRESCHOOL. ALL RIGHTS RESERVED.

HOORAY!

You've added it all up!

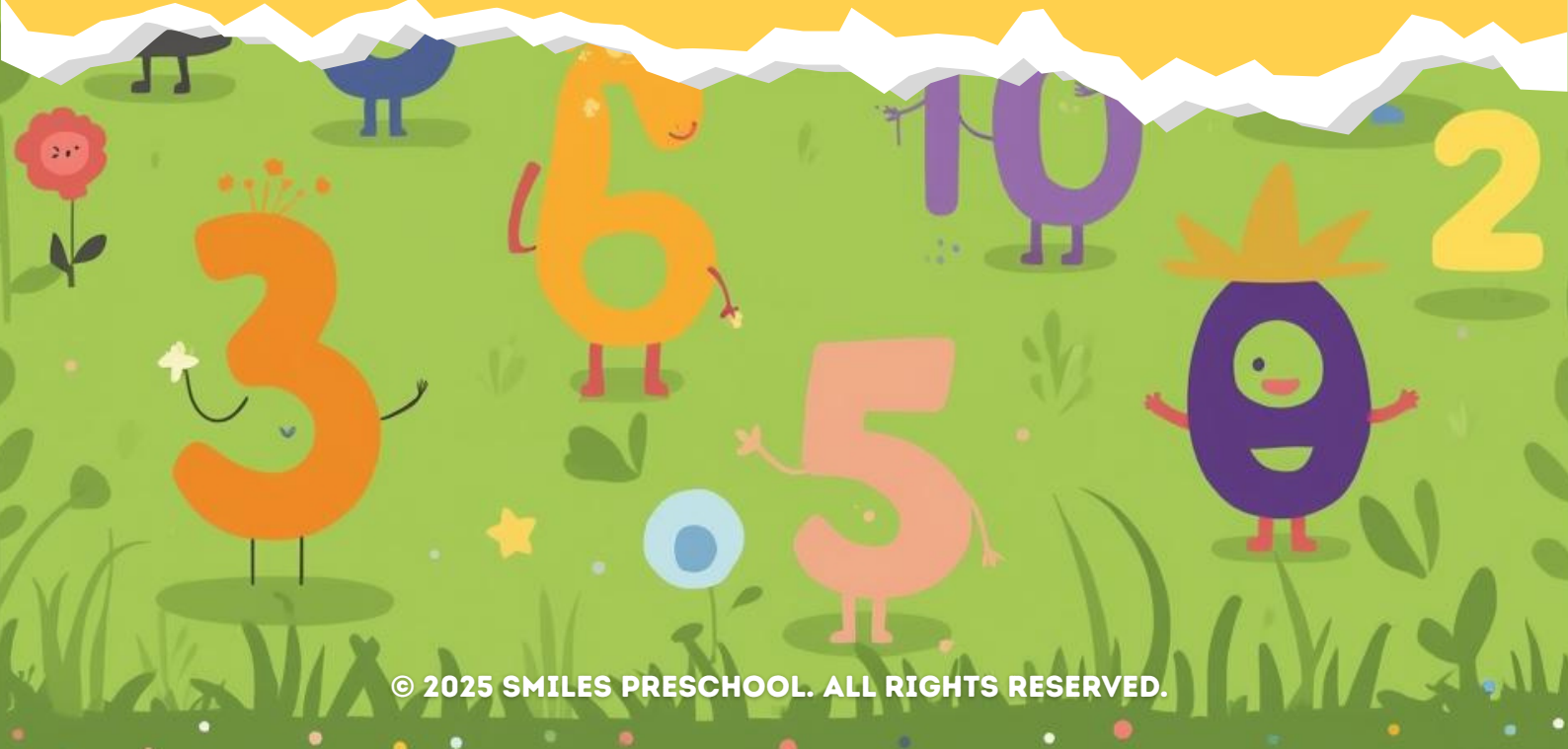

© 2025 SMILES PRESCHOOL. ALL RIGHTS RESERVED.

Smiles
Child Care and Preschool

CERTIFICATE

OF ACHIVEMENT,

This certificate is proudly presented to

_____

For completing the Learning Book **Count With Me (Book 1- ADDITION)**

With your awesome effort and number skills, you've earned the title of **Addition Master**!

Keep counting, keep growing, and keep shining bright!

_____ Parent

_____ Date

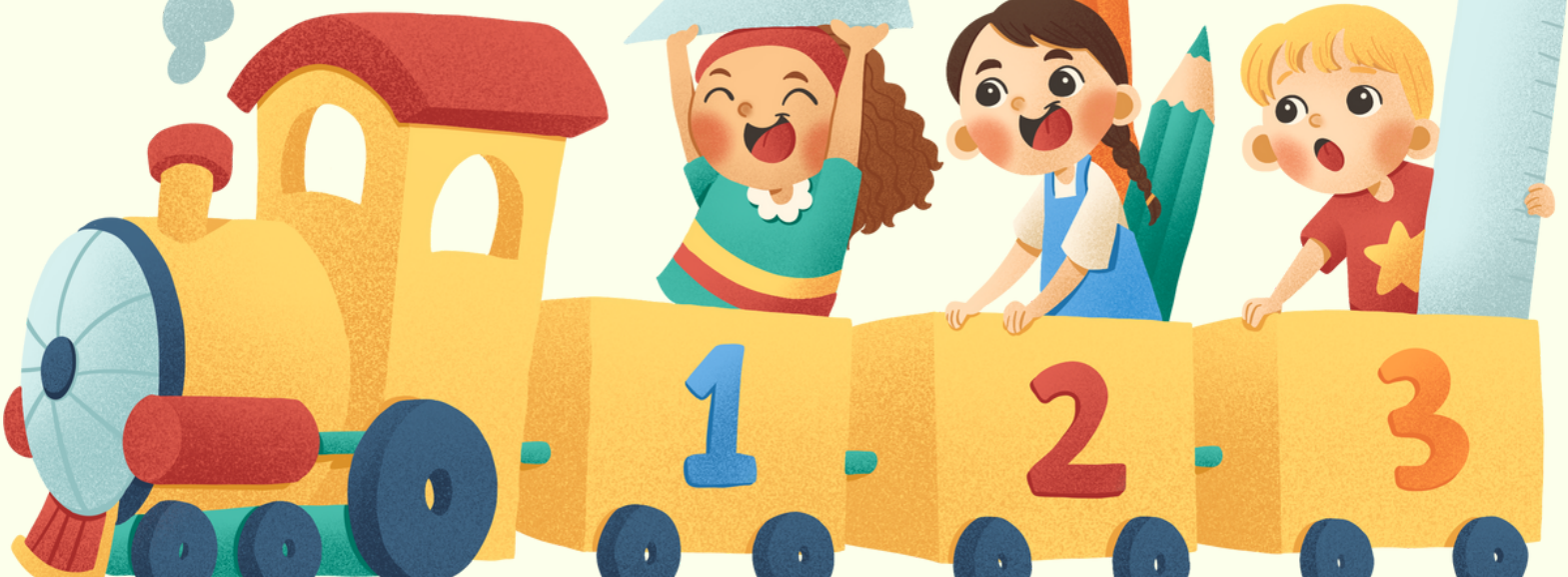

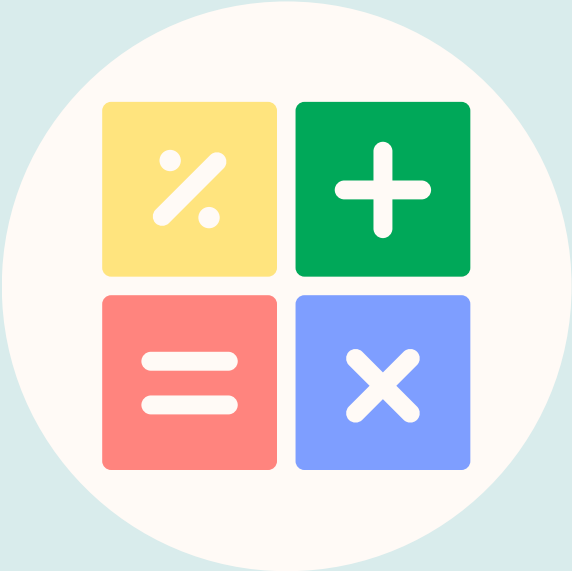

© 2025 Smiles Preschool. All Rights Reserved.